Finki en Pinki tellen van 1 tot 6.
Tel de vogels.

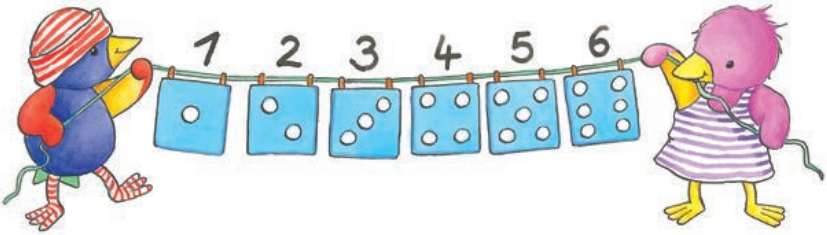

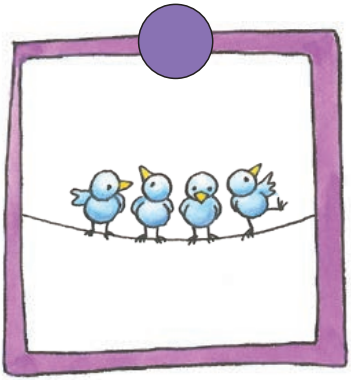

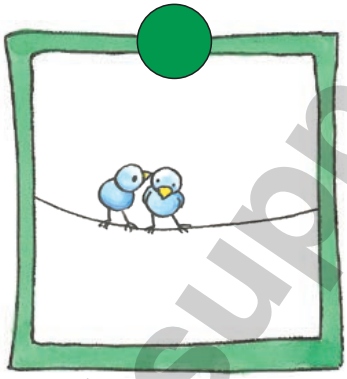

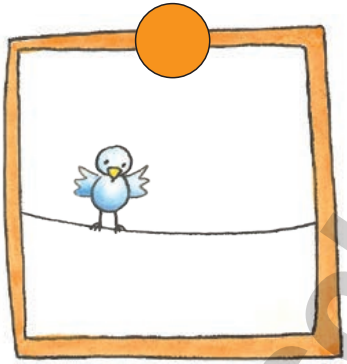

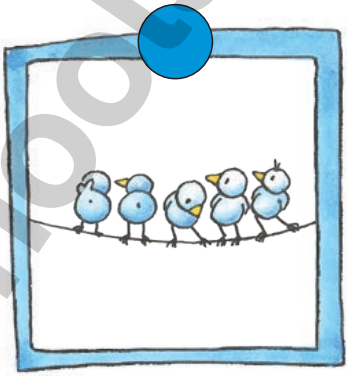

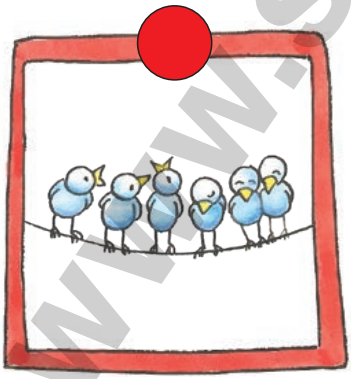

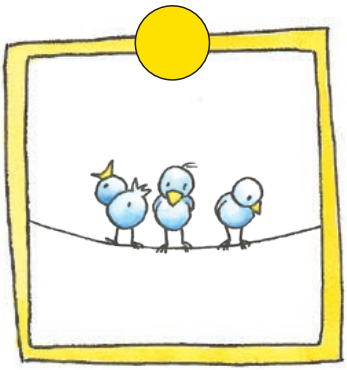

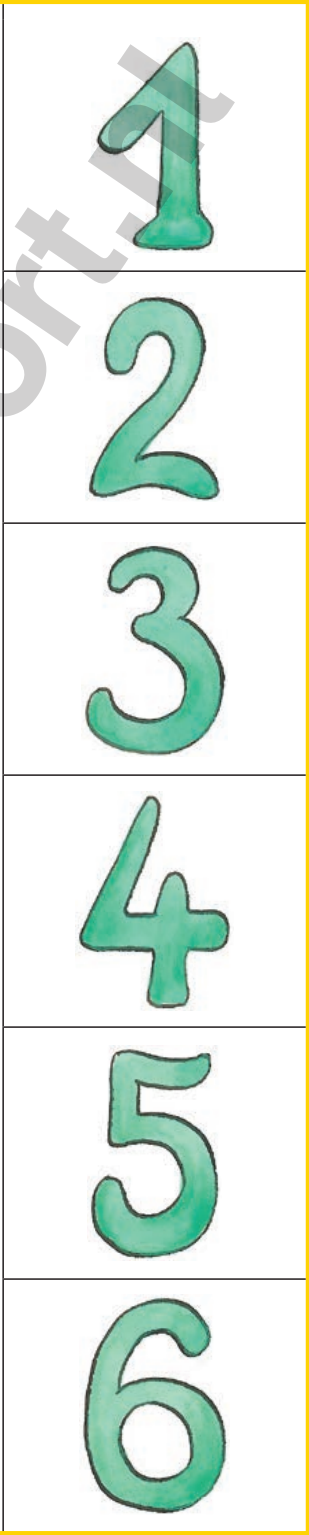

www.schoolsupport.nl

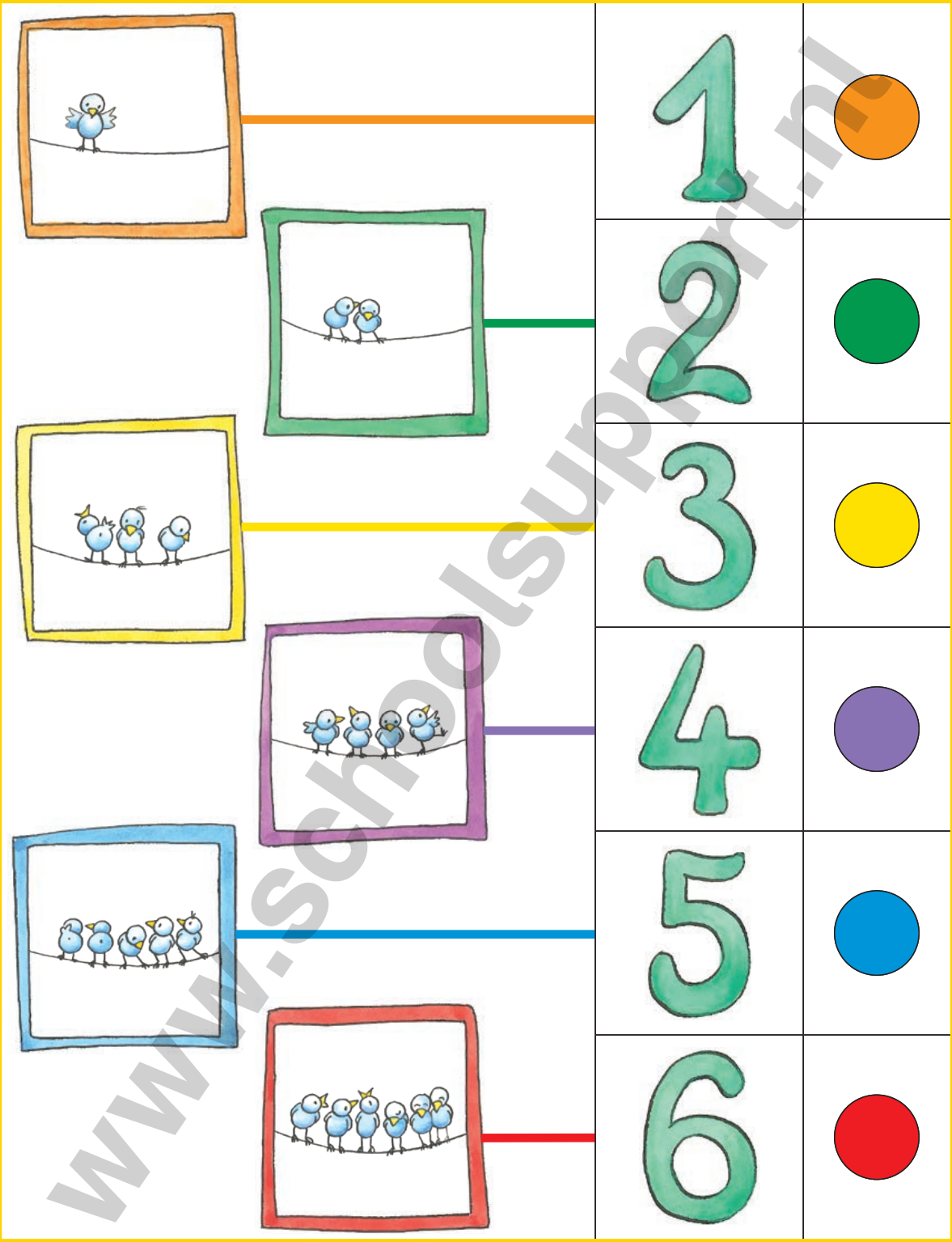

www.schoolsupport.nl

© Finken-Verlag, Duitsland

© Nederlandse bewerking: Schoolsupport - www.schoolsupport.nl/logico

Finki en Pinki tellen van 1 tot 6.
Tel en vergelijk.

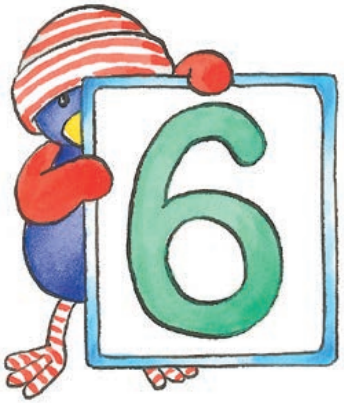

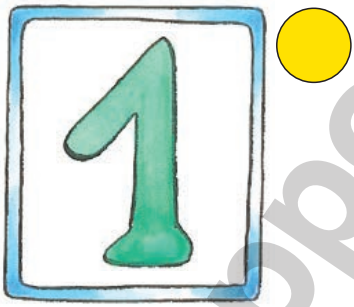

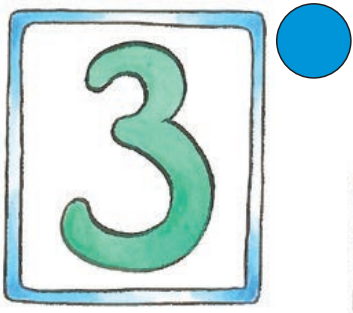

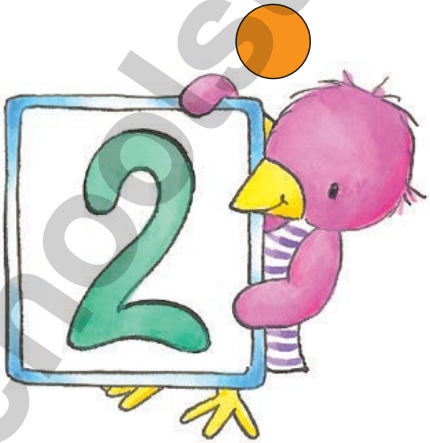

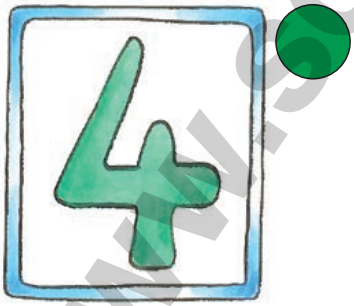

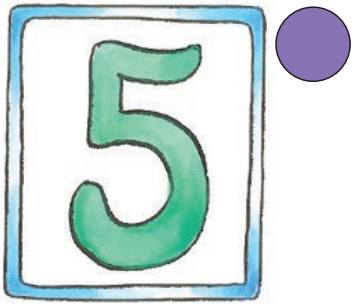

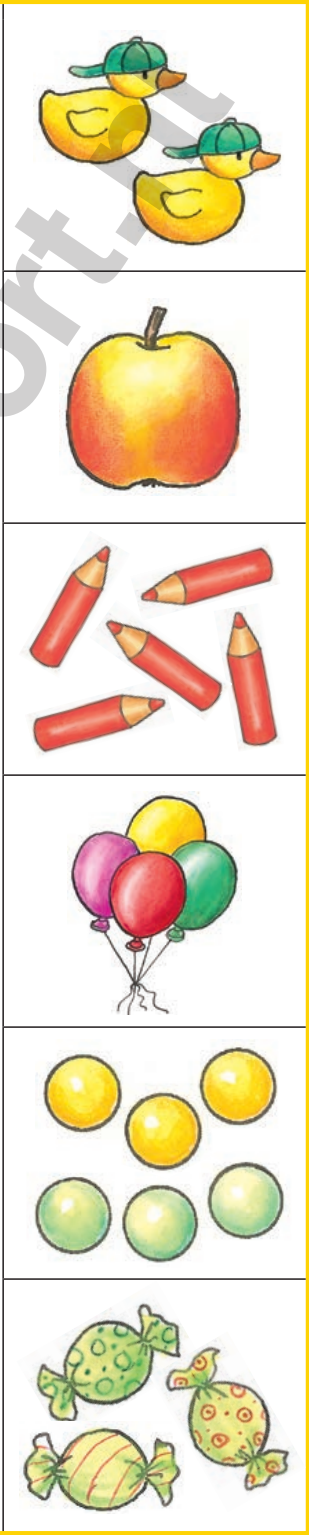

www.schoolsupport.nl

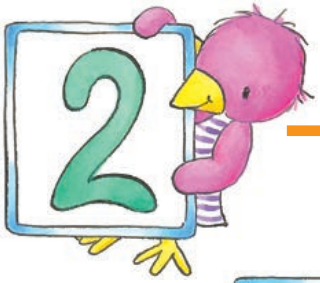

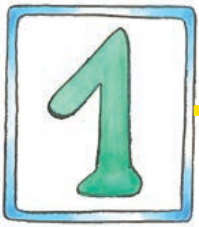

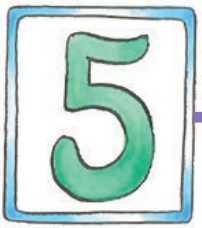

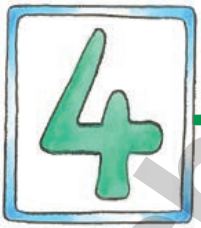

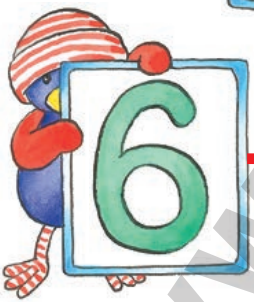

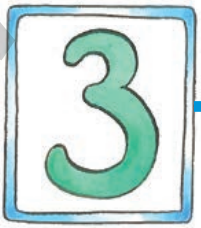

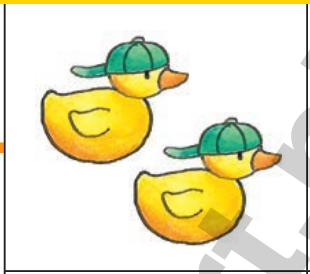

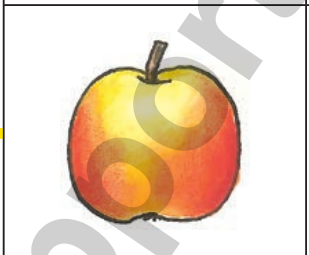

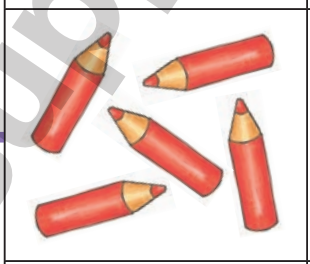

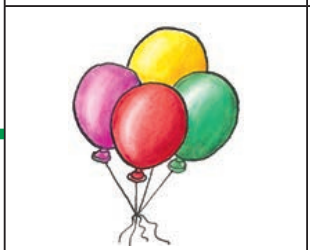

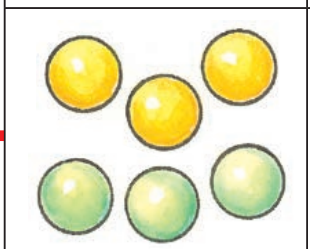

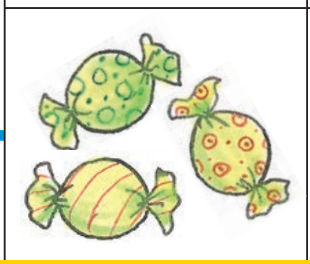

www.schoolsupport.nl

© Finken-Verlag, Duitsland

© Nederlandse bewerking: Schoolsupport - www.schoolsupport.nl/logico

Finki en Pinki tellen van 5 tot 10.
Tel en vergelijk.

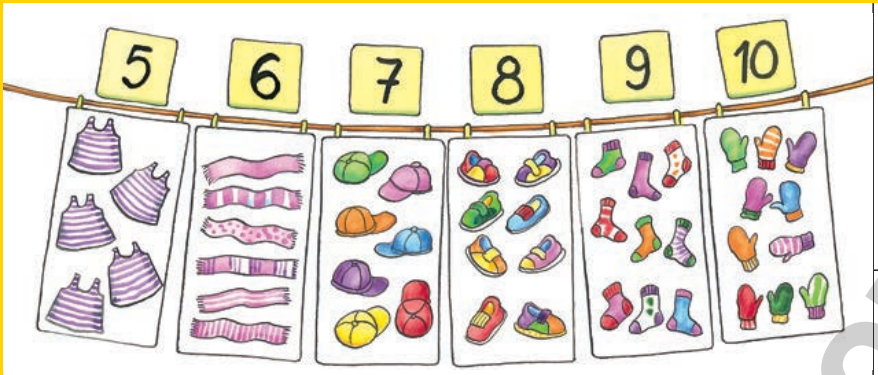

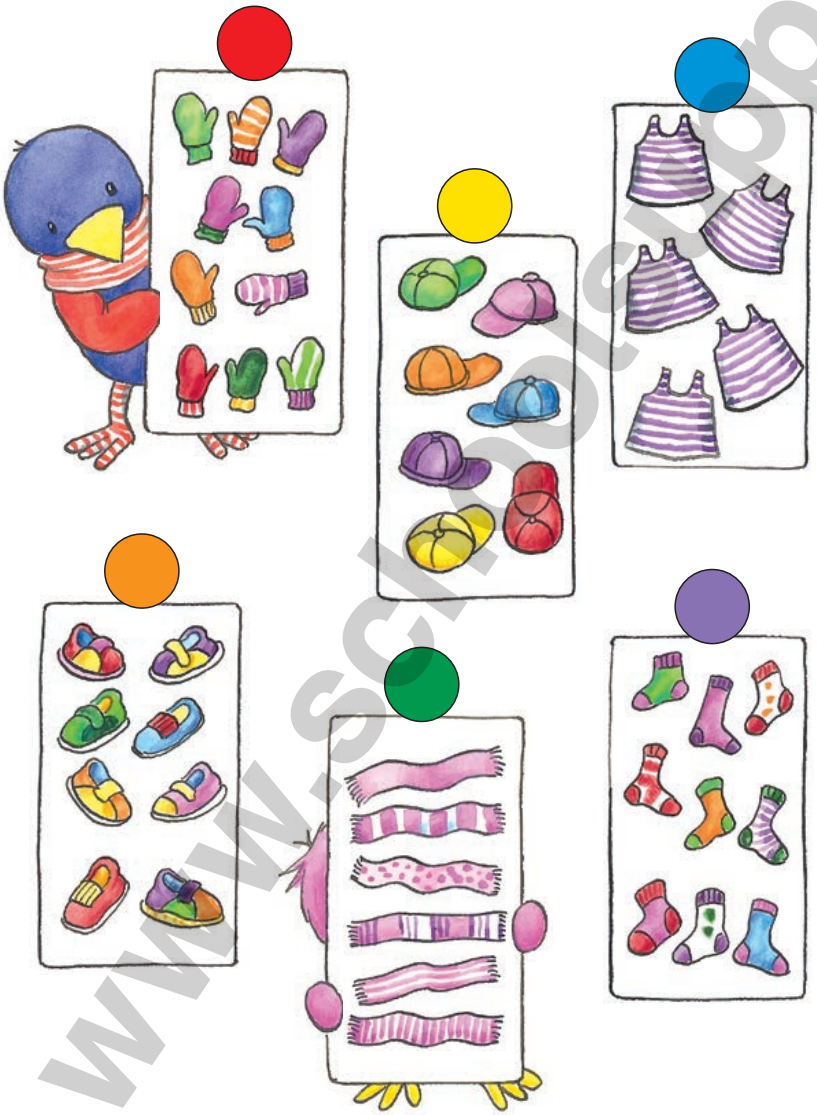

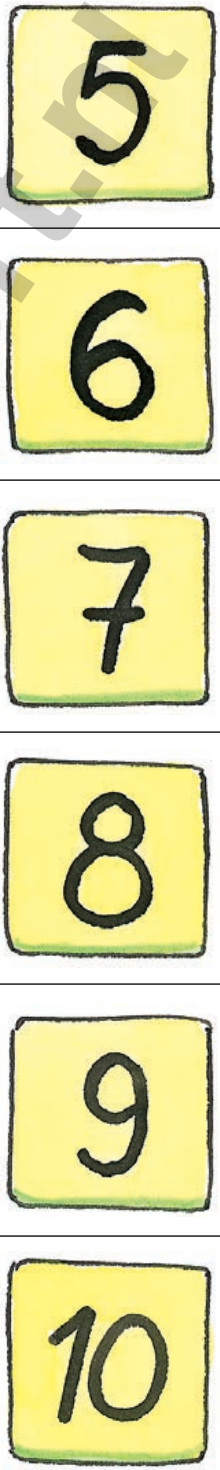

www.schoolsupport.nl

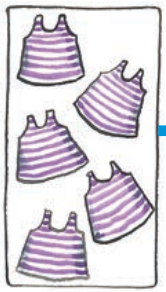

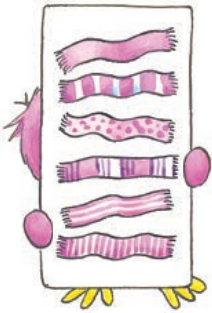

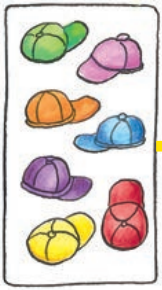

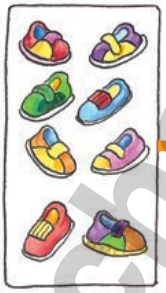

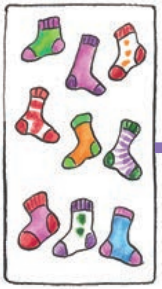

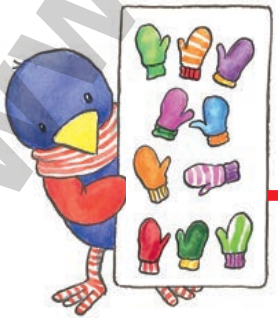

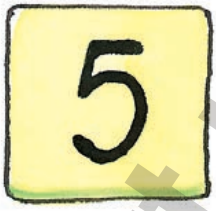

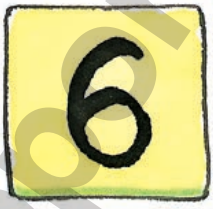

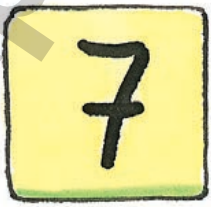

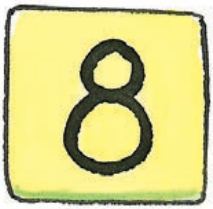

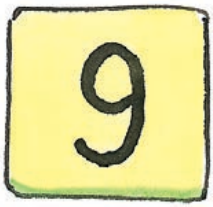

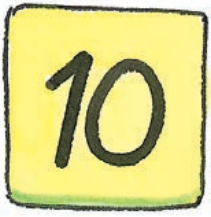

www.schoolsupport.nl

© Finken-Verlag, Duitsland

© Nederlandse bewerking: Schoolsupport - www.schoolsupport.nl/logico

Finki past op de dieren.
Tel de dieren.

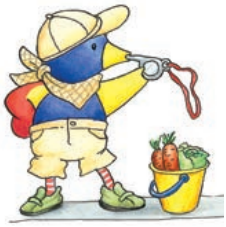

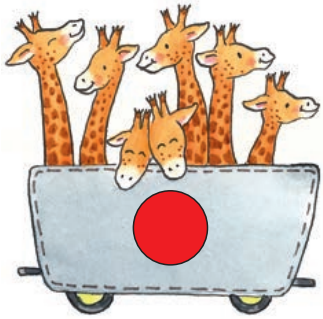

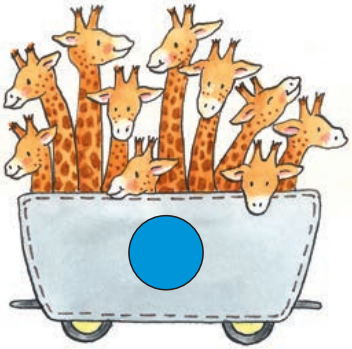

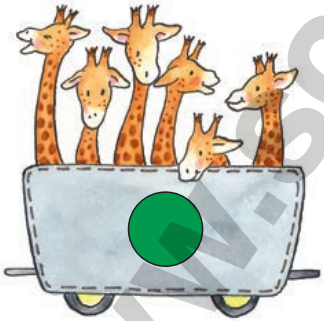

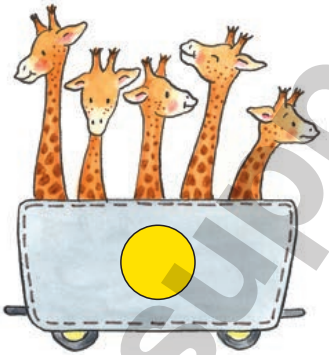

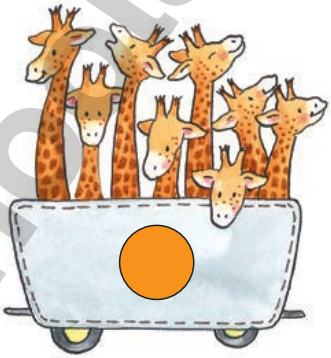

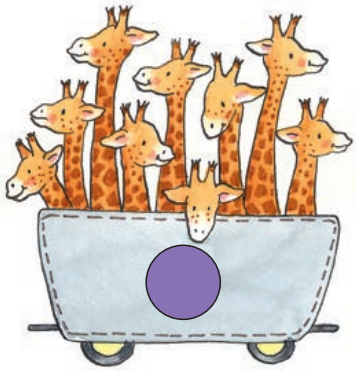

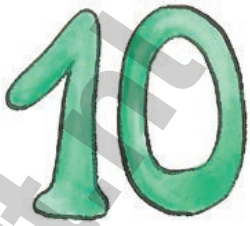

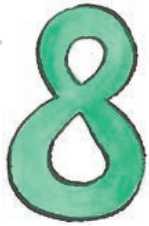

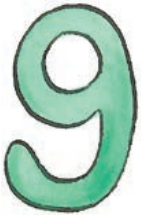

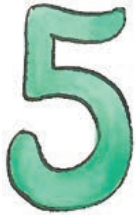

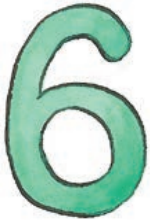

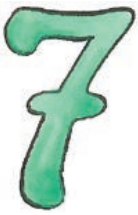

www.schoolsupport.nl

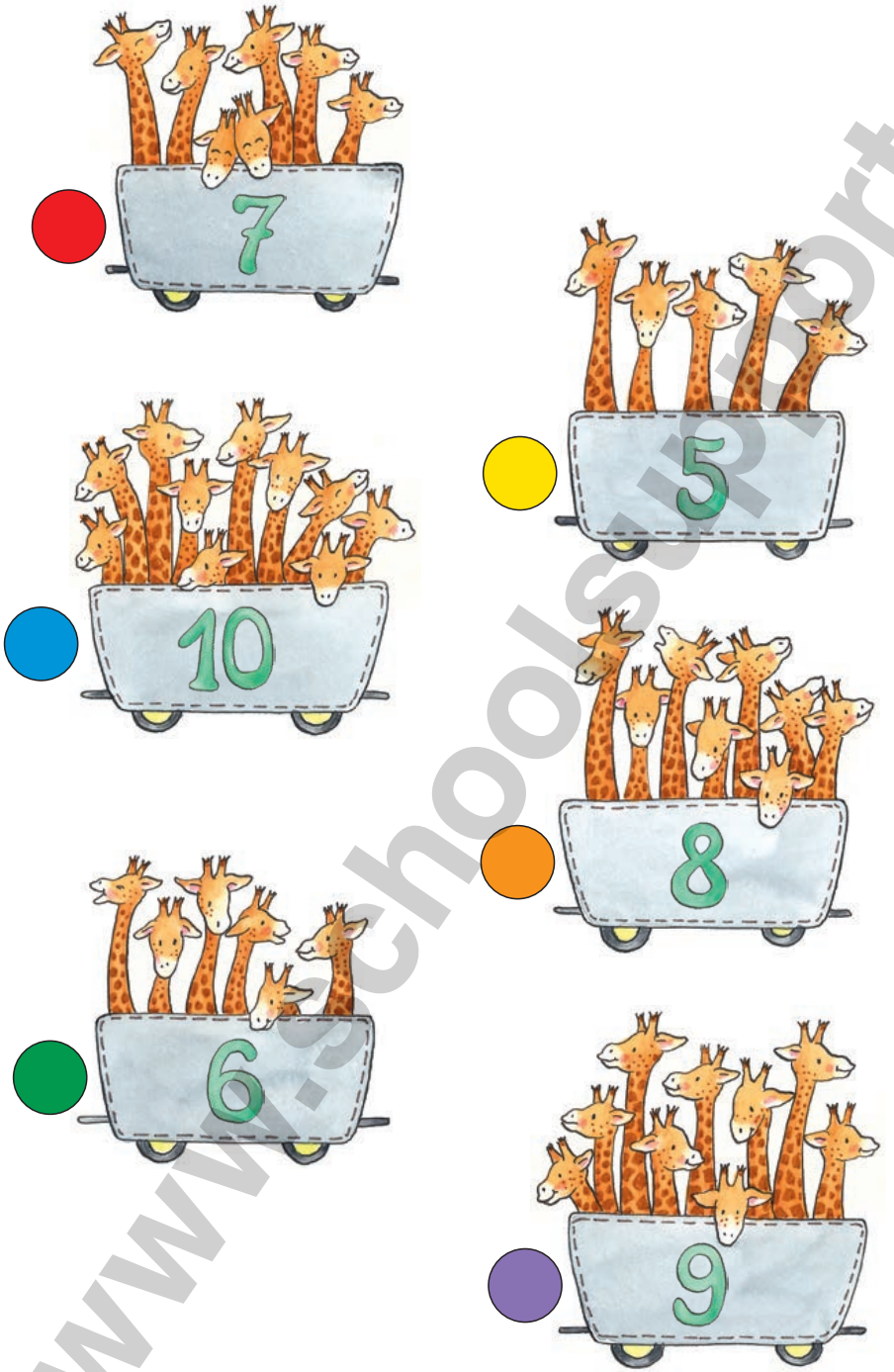

www.schoolsupport.nl

© Finken-Verlag, Duitsland

© Nederlandse bewerking: Schoolsupport - www.schoolsupport.nl/logico

Alles door elkaar.
Zoek goed en tel.

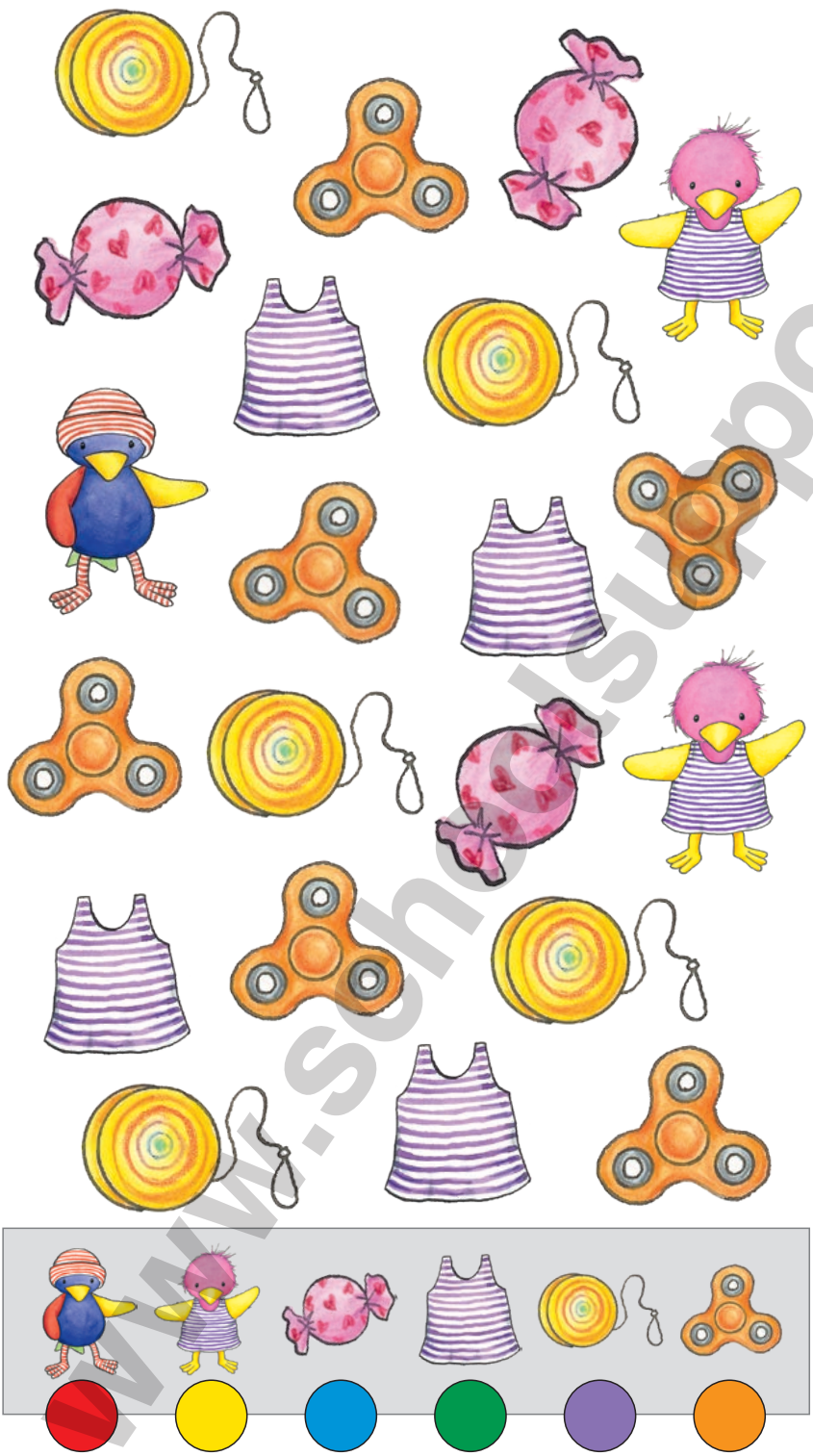

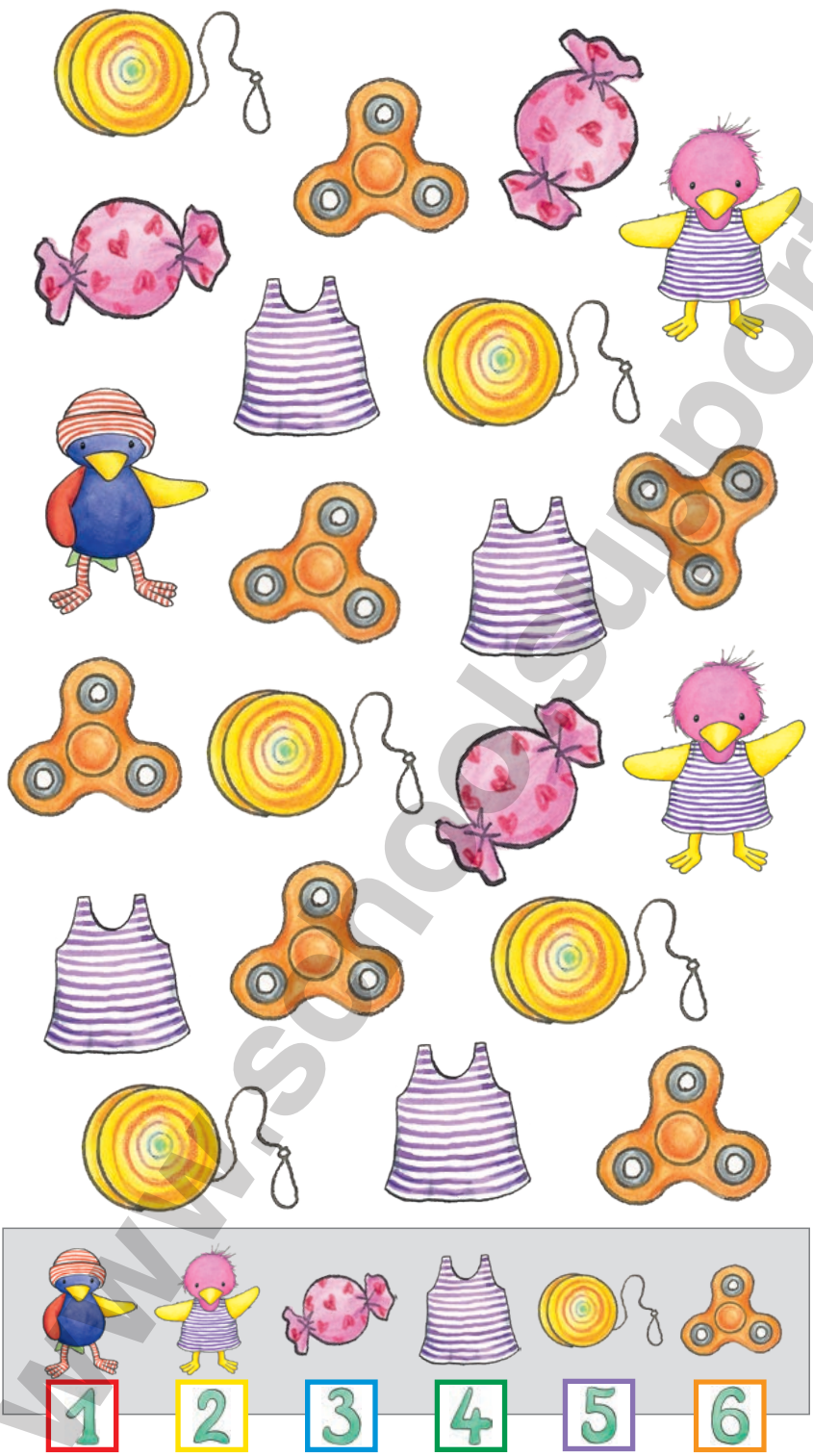

3

2

4

5

1

6

www.schoolsupport.nl

www.schoolsupport.nl

© Finken-Verlag, Duitsland

© Nederlandse bewerking: Schoolsupport - www.schoolsupport.nl/logico

Alles door elkaar.
Zoek goed en tel.

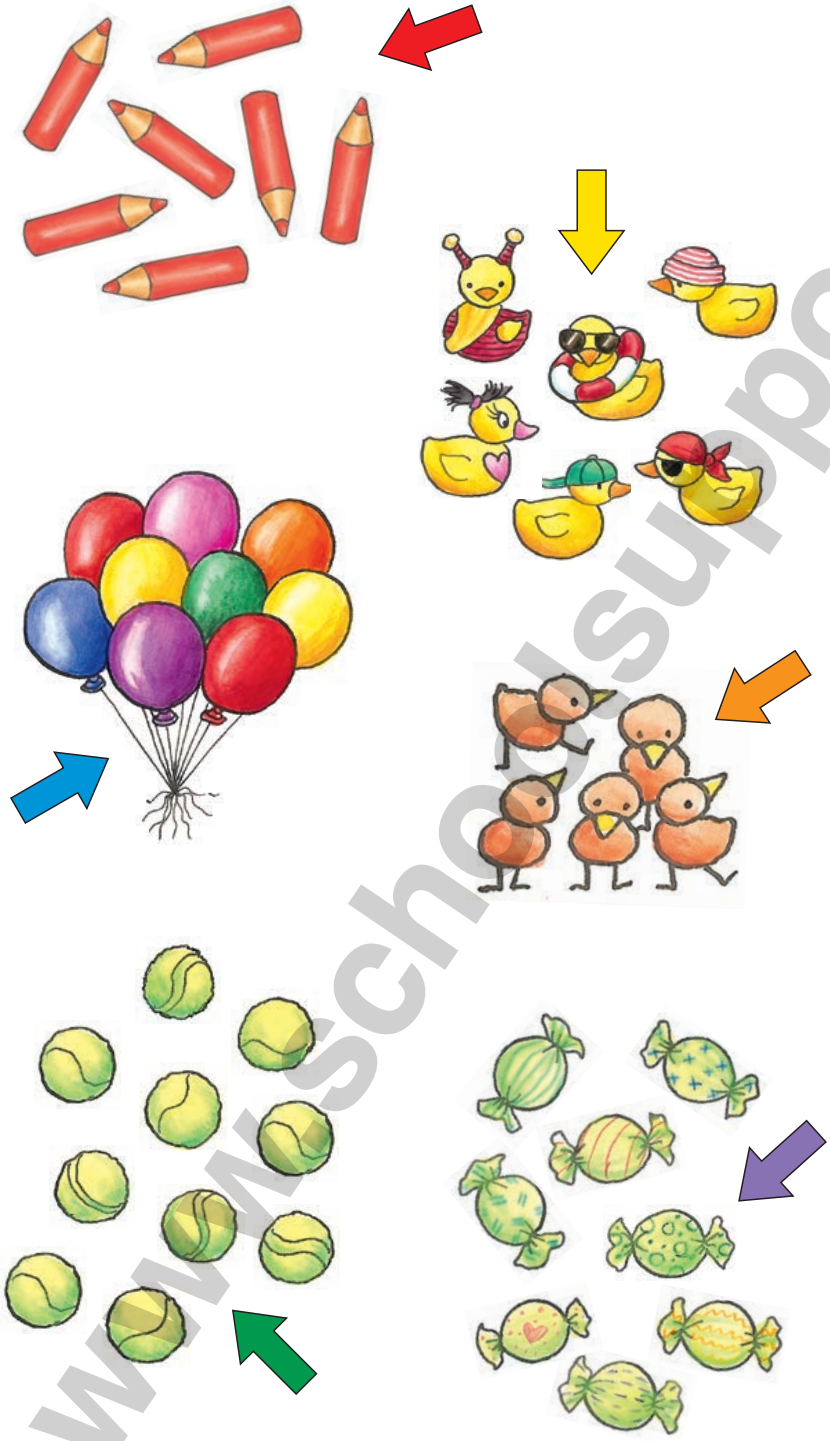

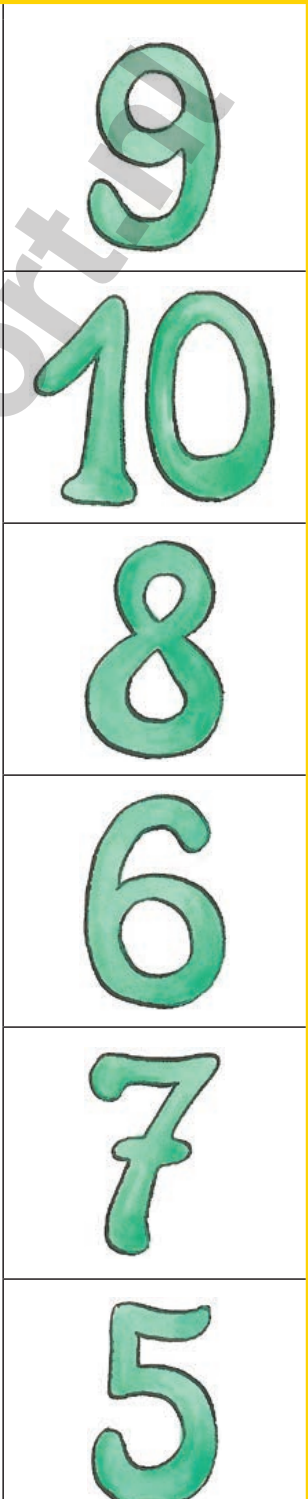

www.schoolsupport.nl

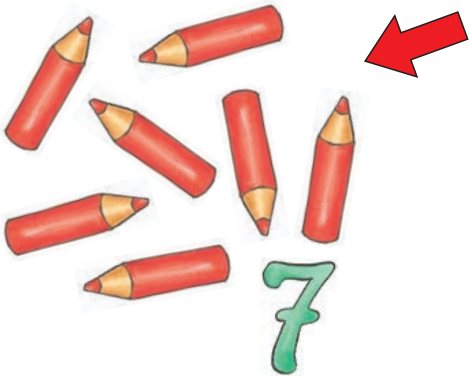

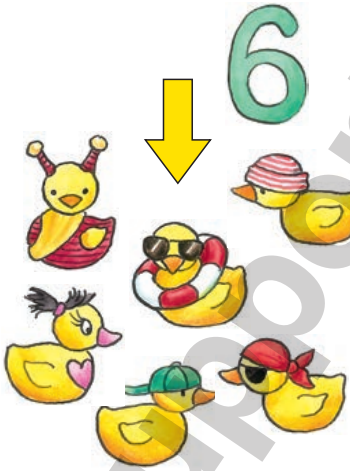

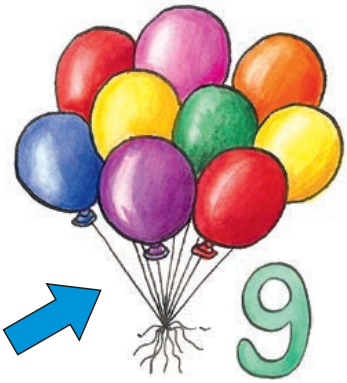

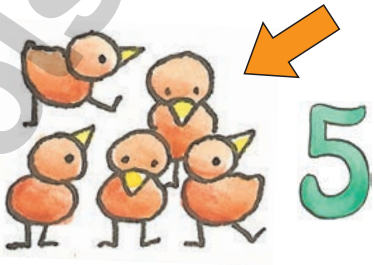

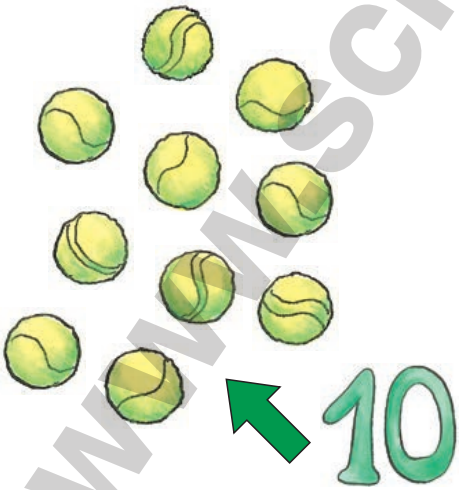

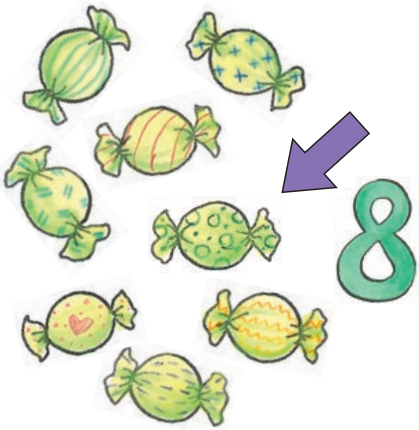

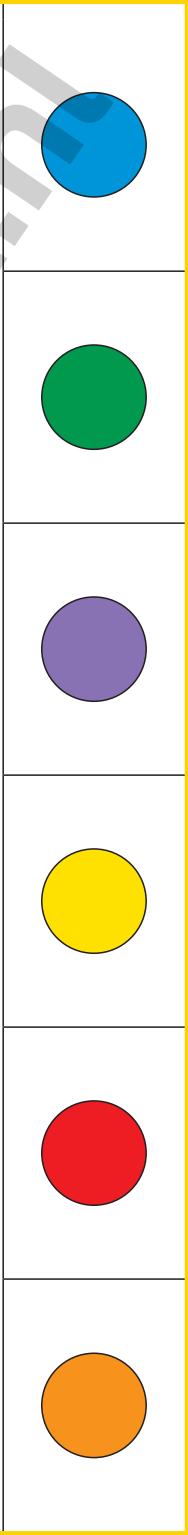

www.schoolsupport.nl

© Finken-Verlag, Duitsland

© Nederlandse bewerking: Schoolsupport - www.schoolsupport.nl/logico

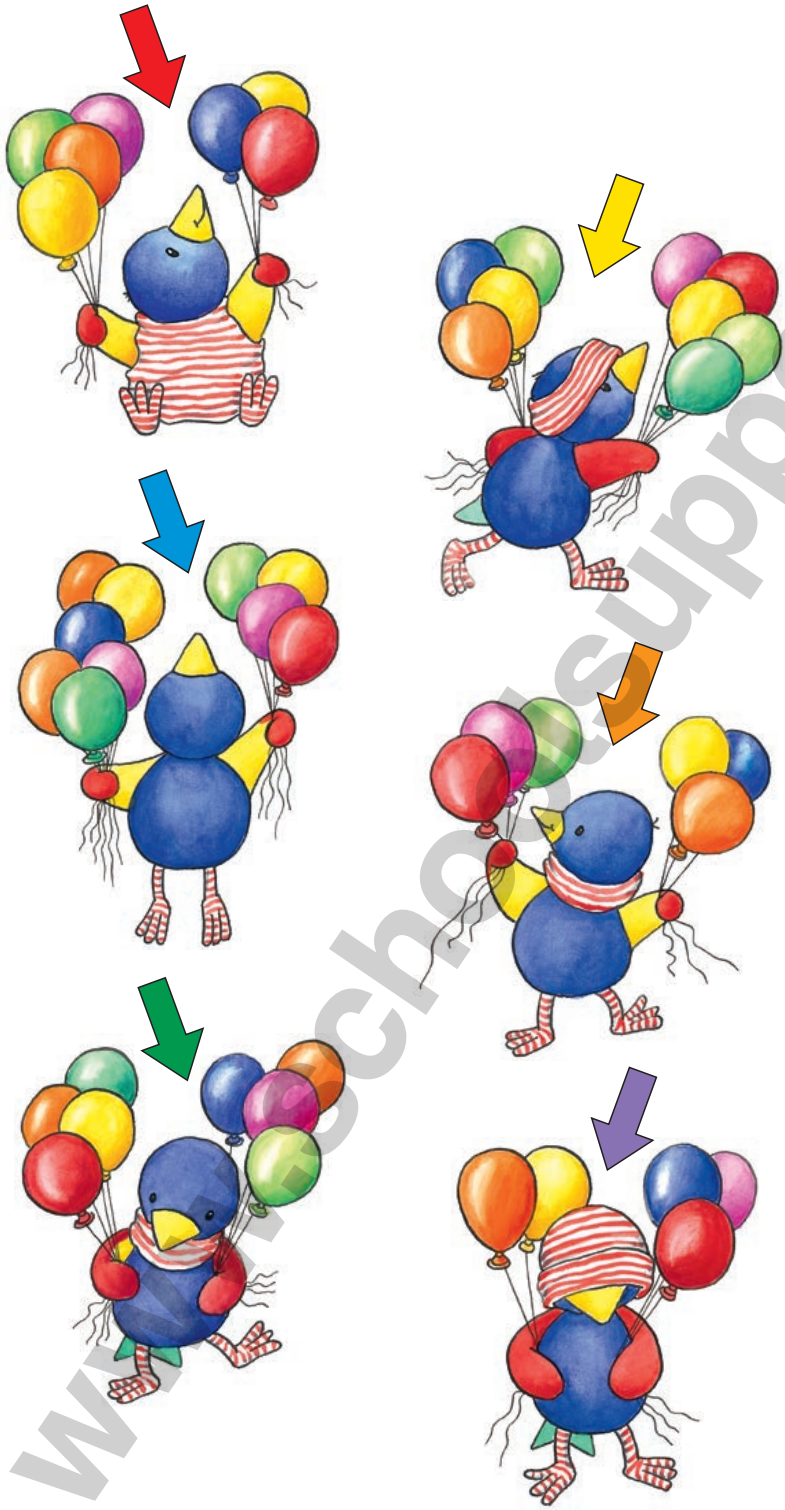

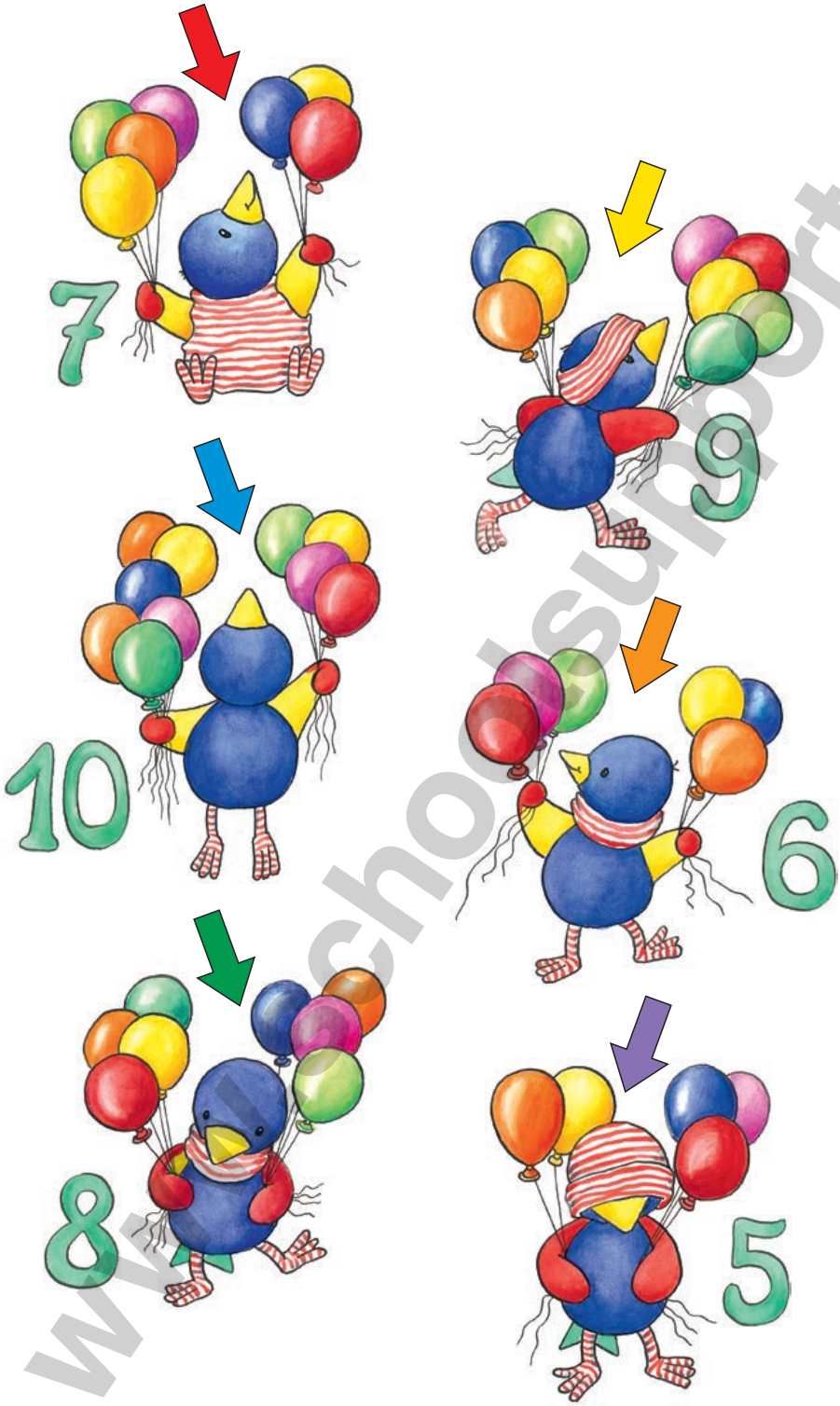

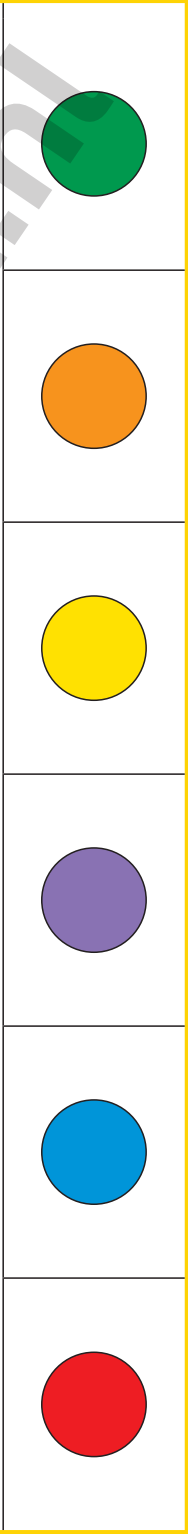

Finki telt de ballonnen.
Hoeveel zijn er?

8

6

9

5

10

7

www.schoolsupport.nl

www.schoolsupport.nl

© Finken-Verlag, Duitsland

© Nederlandse bewerking: Schoolsupport - www.schoolsupport.nl/logico

Pinky telt de bloemen.
Hoeveel zijn er?

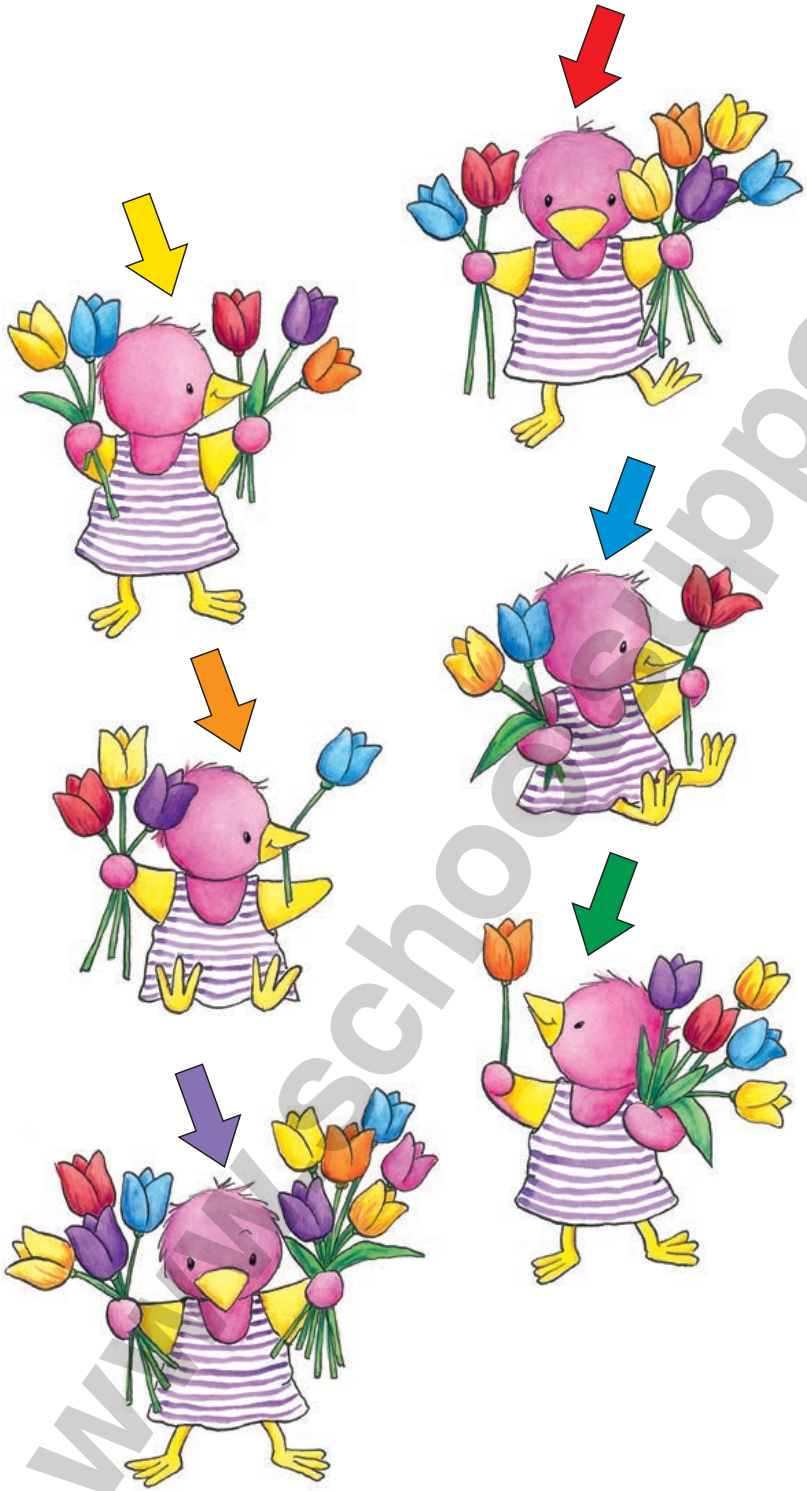

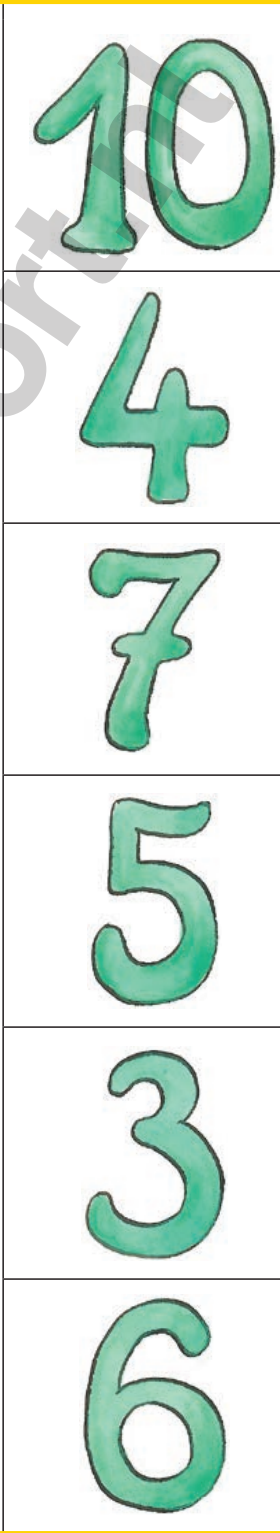

www.schoolsupport.nl

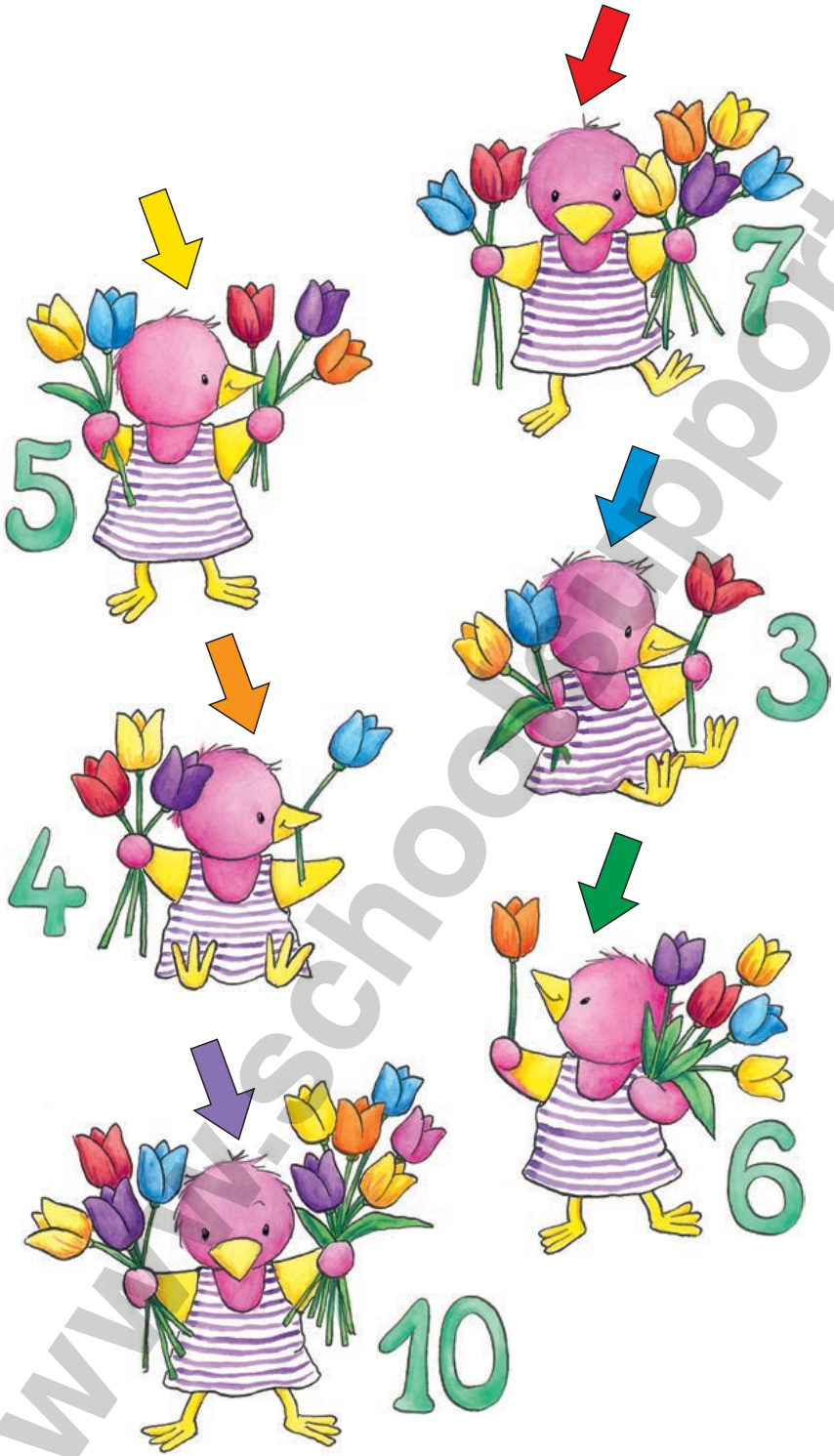

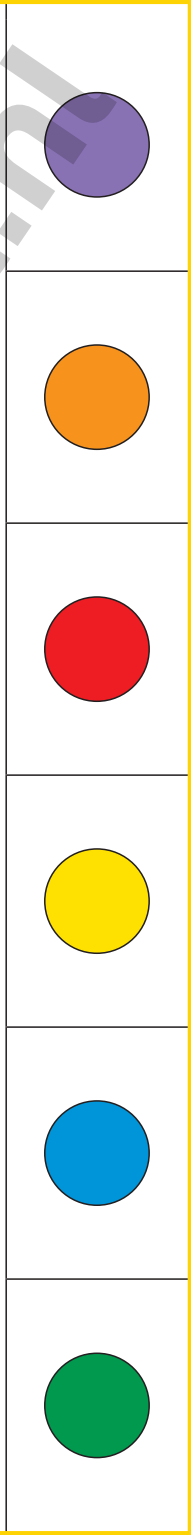

www.schoolsupport.nl

© Finken-Verlag, Duitsland

© Nederlandse bewerking: Schoolsupport - www.schoolsupport.nl/logico

Truitjes in de was.
Welk truitje is weg?

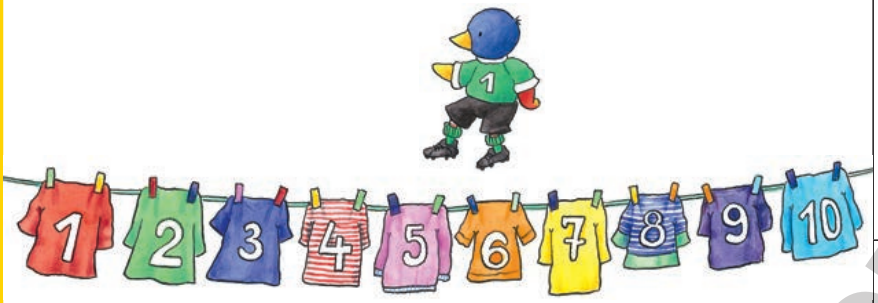

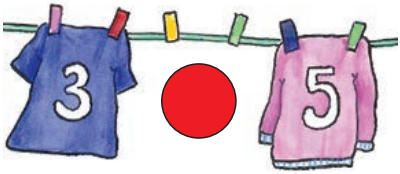

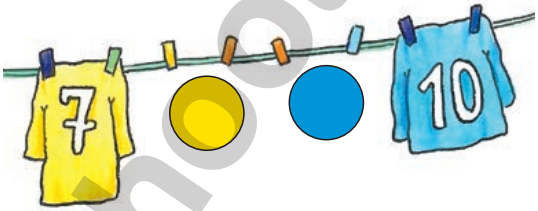

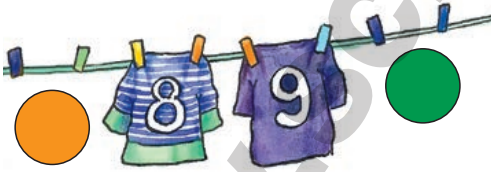

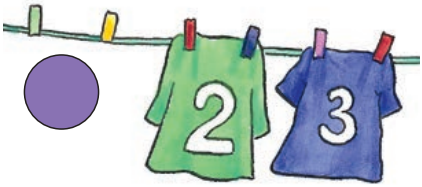

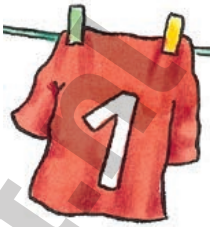

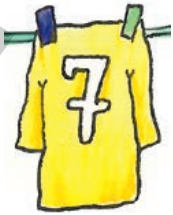

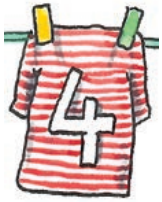

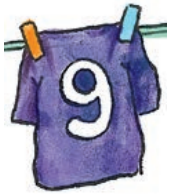

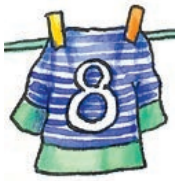

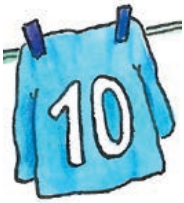

www.schoolsupport.nl

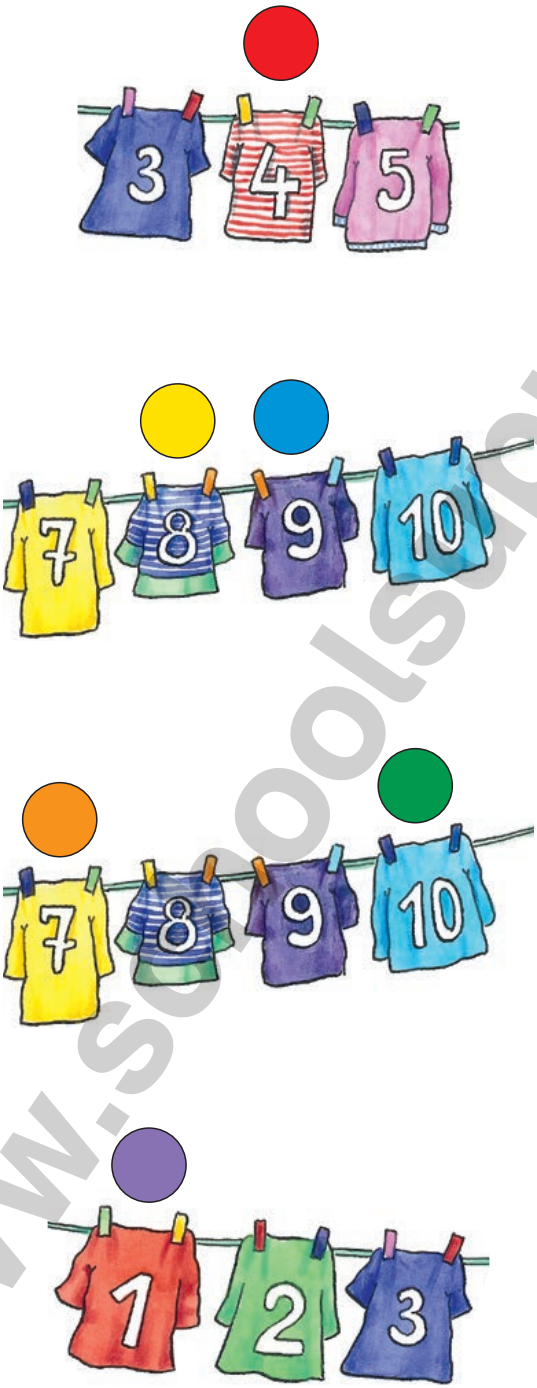

www.schoolsupport.nl

© Finken-Verlag, Duitsland

© Nederlandse bewerking: Schoolsupport - www.schoolsupport.nl/logico

Pinki hinkelt.
Welk getal is weg?

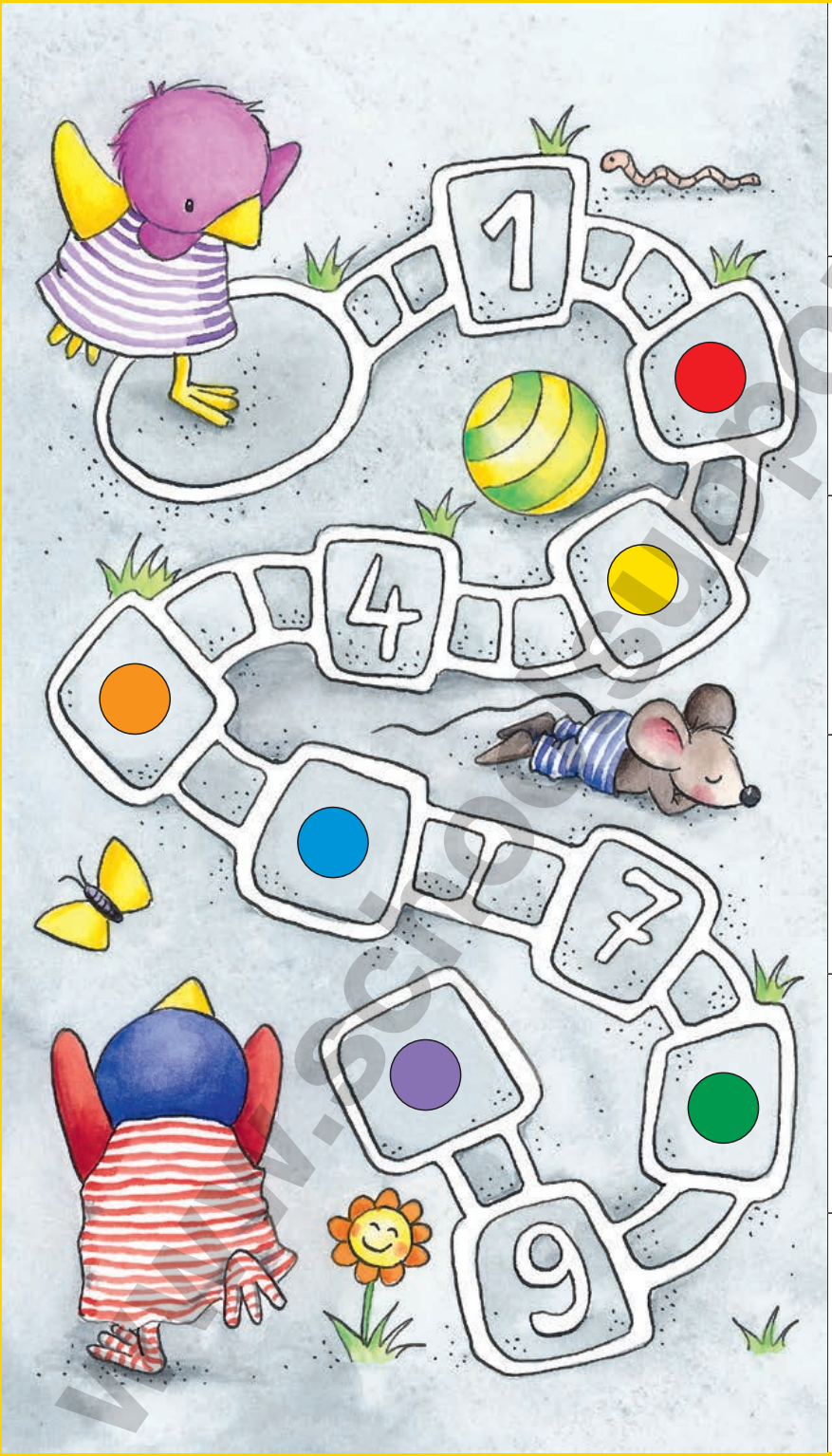

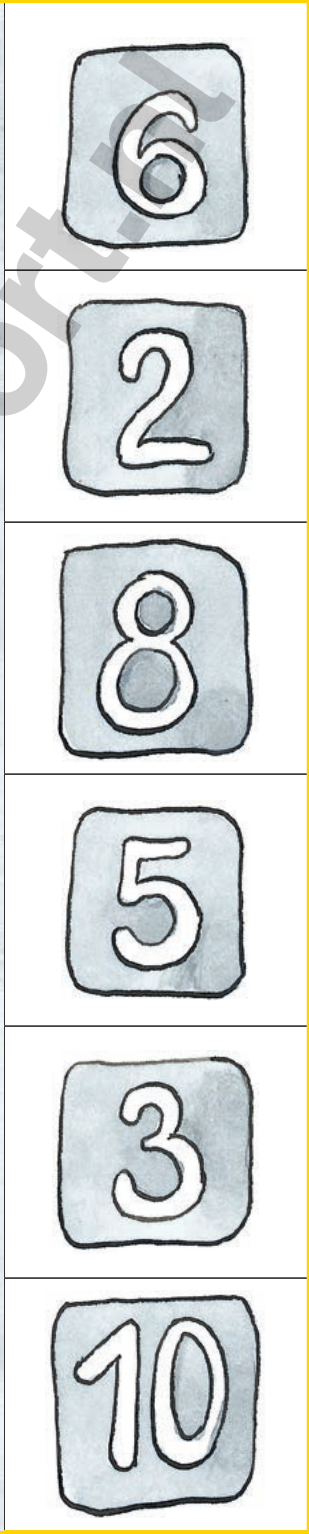

www.schoolsupport.nl

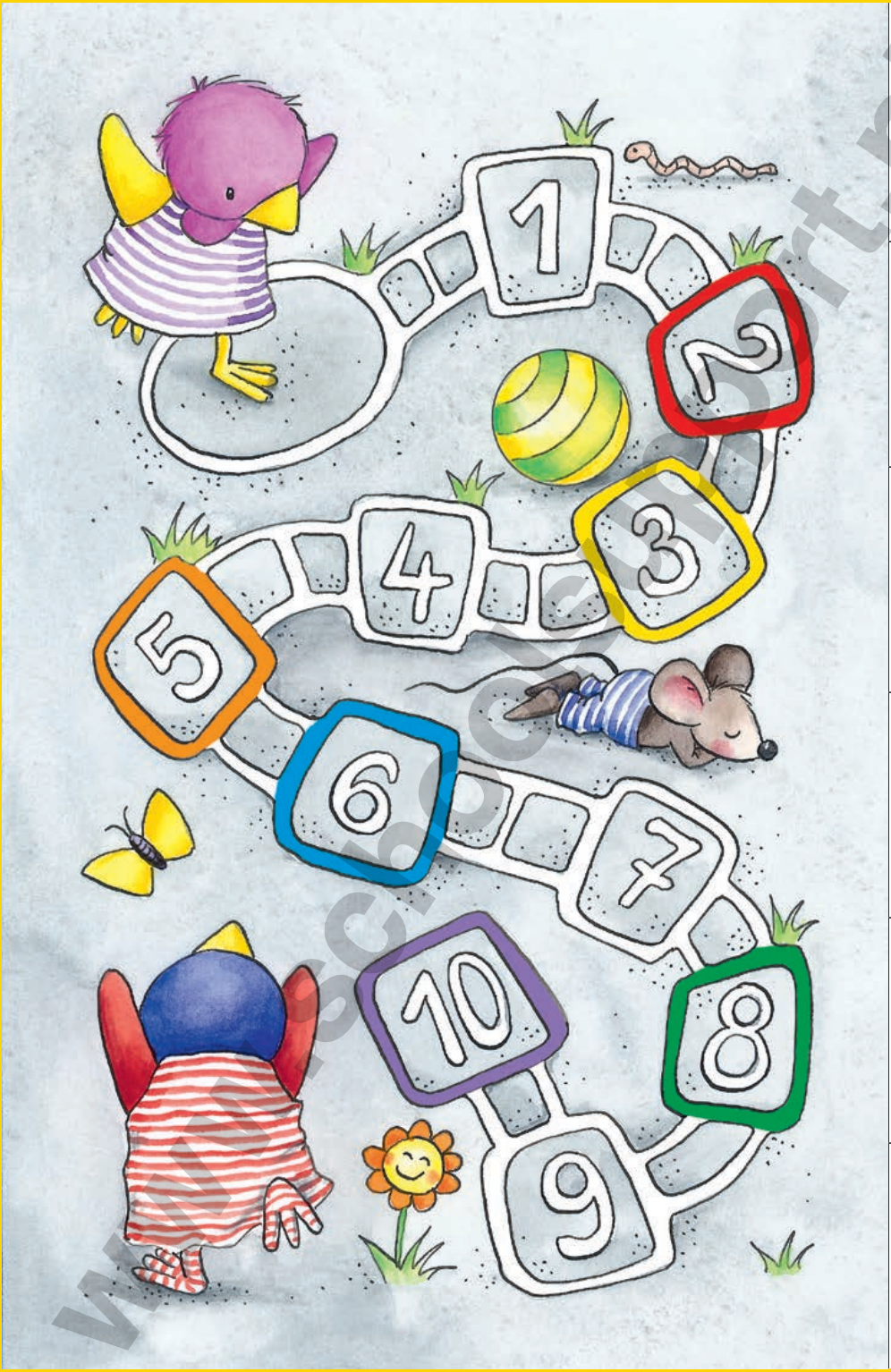

www.schoolsupport.nl

© Finken-Verlag, Duitsland

© Nederlandse bewerking: Schoolsupport - www.schoolsupport.nl/logico

Alle muizen op een rij.
Welke muis is weg?

11

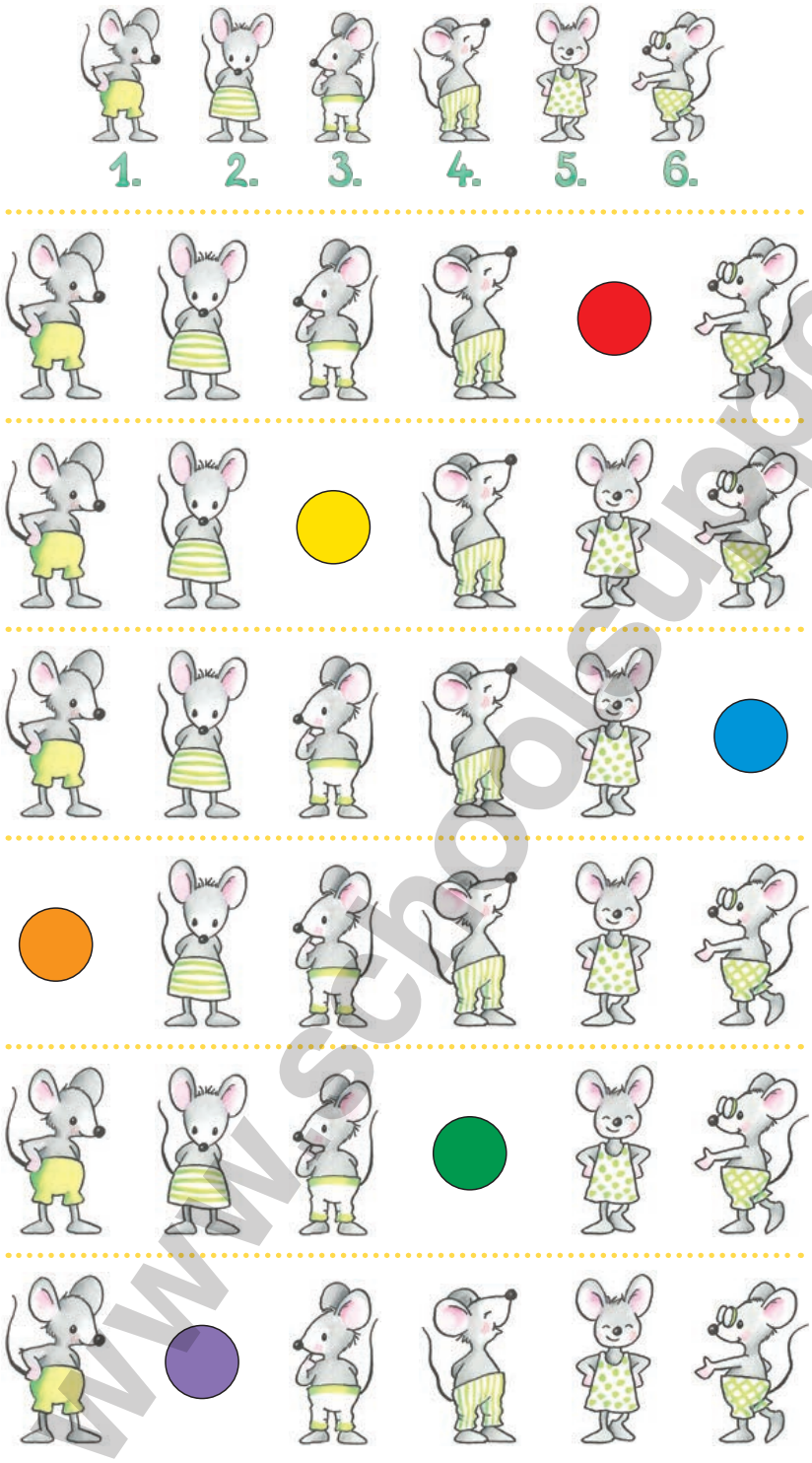

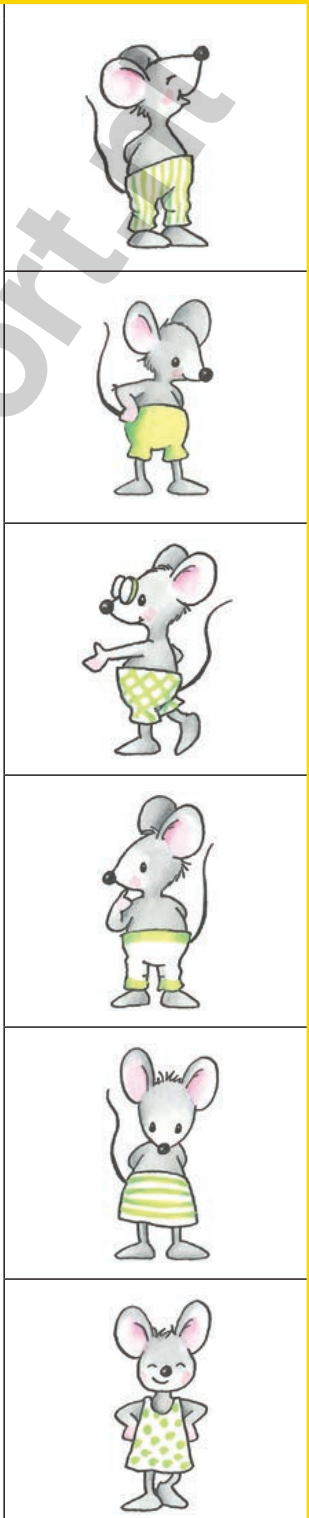

www.schoolsupport.nl

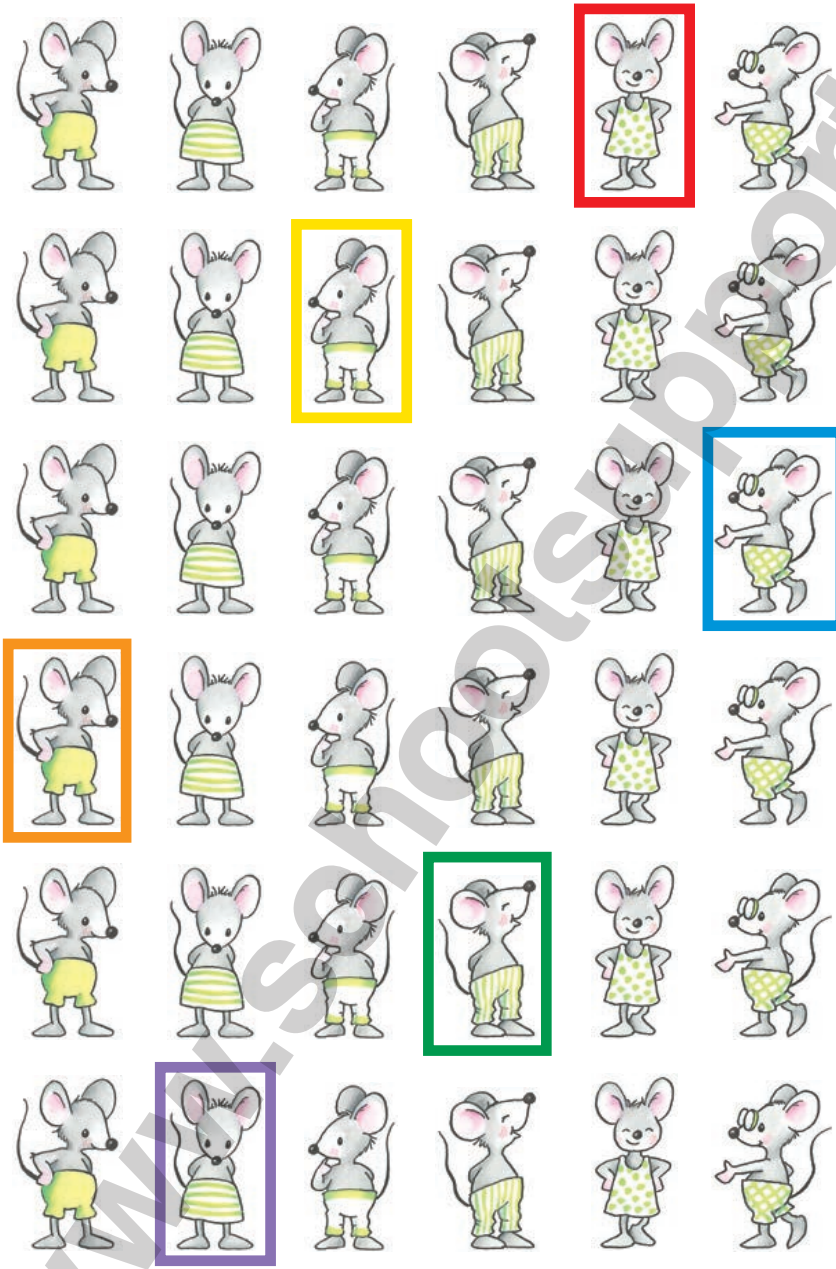

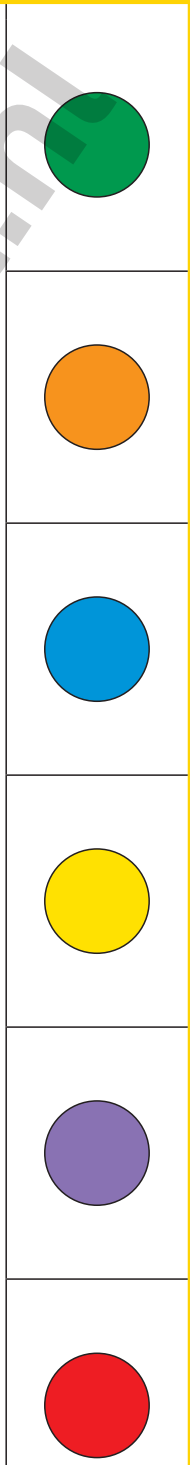

www.schoolsupport.nl

© Finken-Verlag, Duitsland

© Nederlandse bewerking: Schoolsupport - www.schoolsupport.nl/logico

Alle eenden op een rij.
Welke eend is weg?

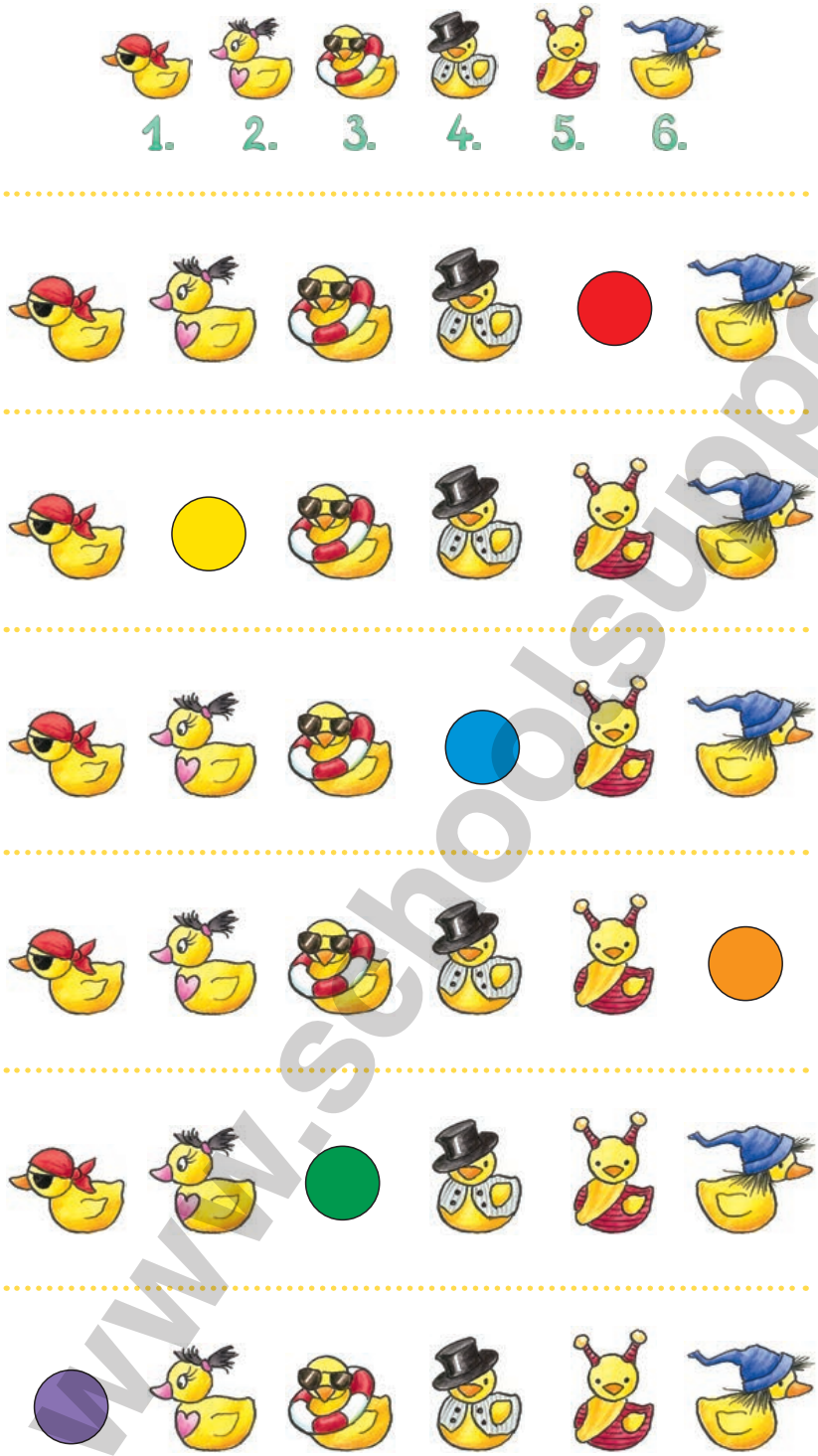

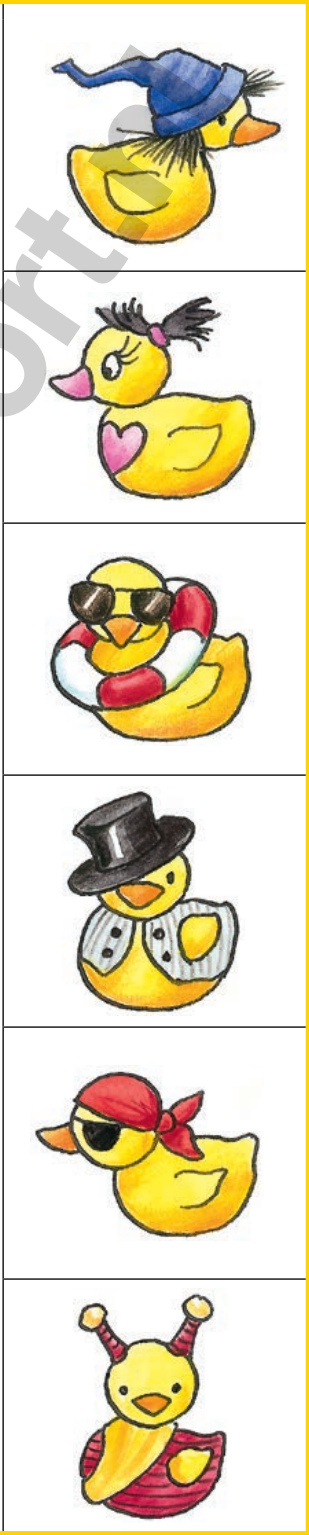

www.schoolsupport.nl

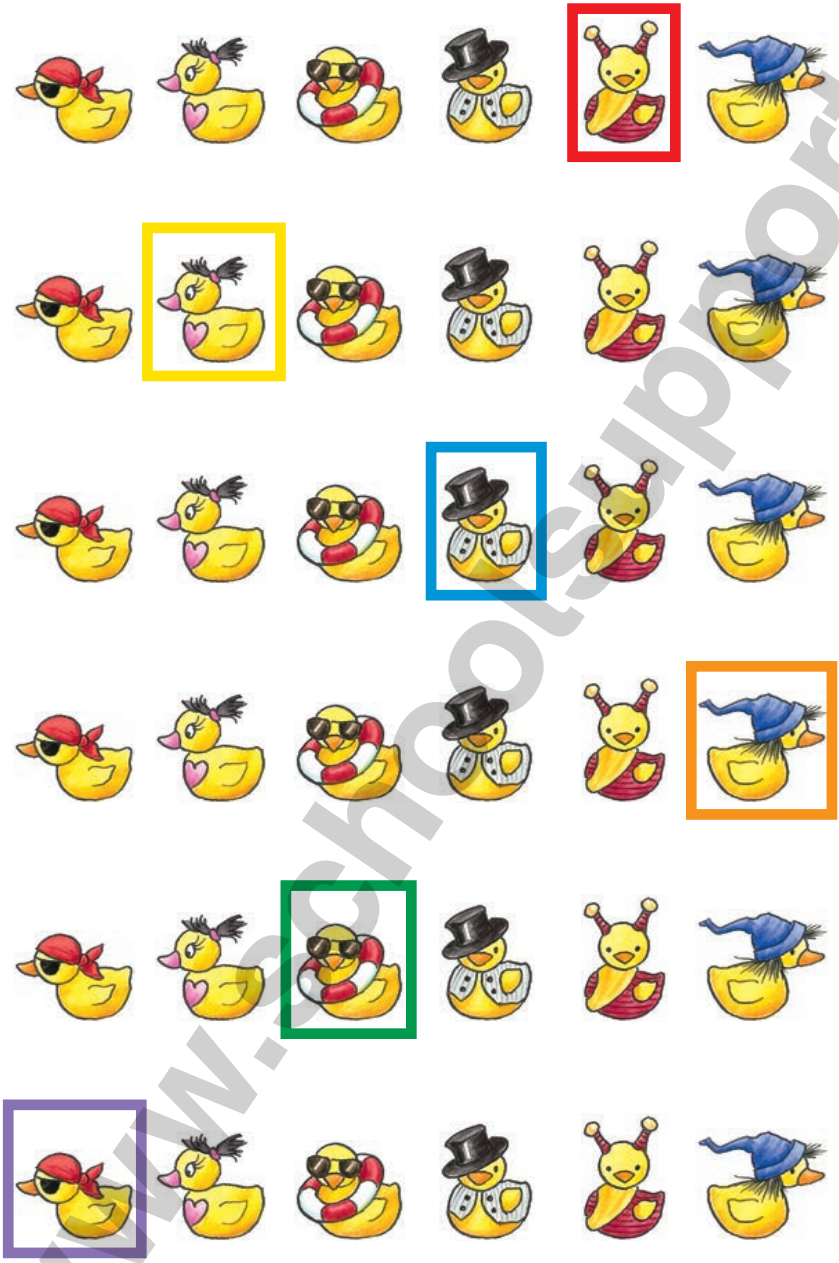

www.schoolsupport.nl

© Finken-Verlag, Duitsland

© Nederlandse bewerking: Schoolsupport - www.schoolsupport.nl/logico

Finki en Pinki tellen en vergelijken. Welk net heeft meer ballen?

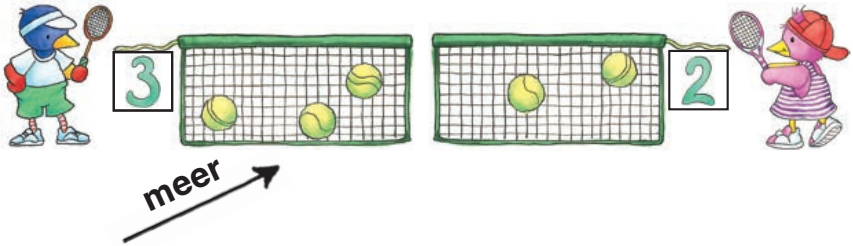

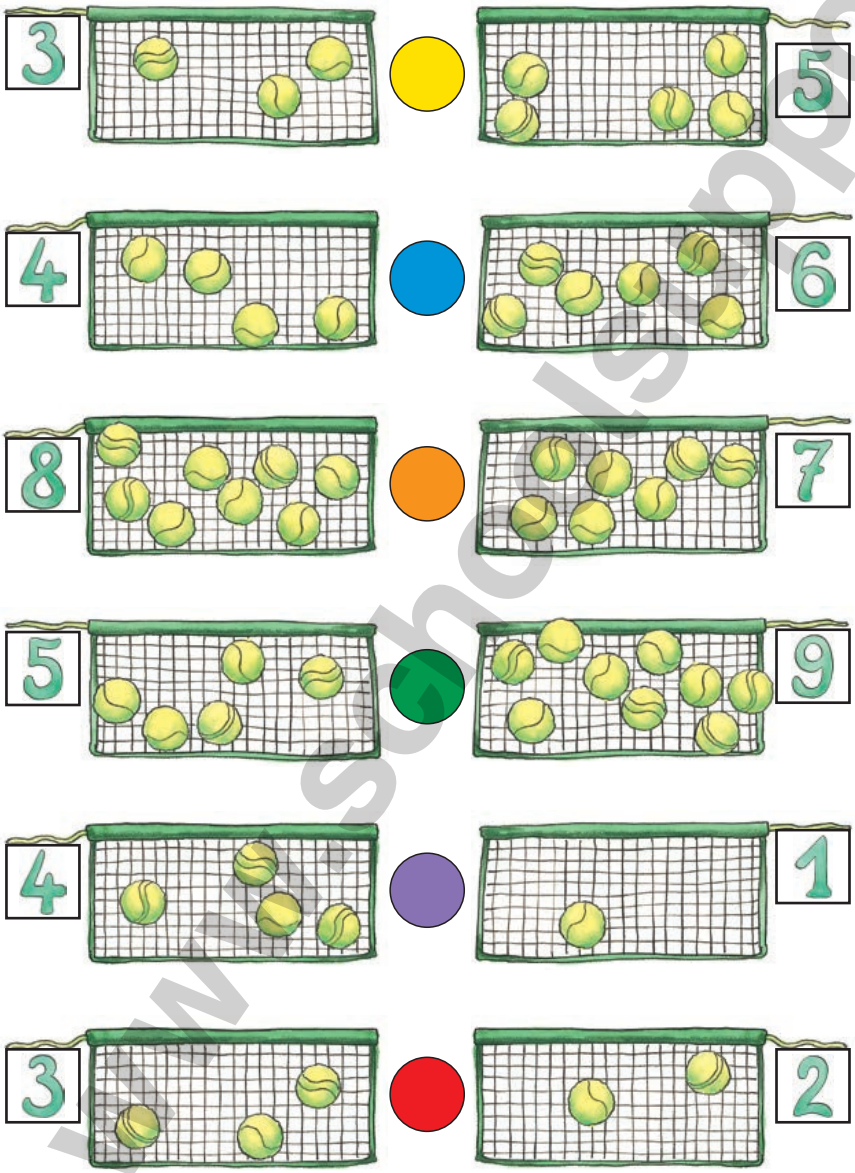

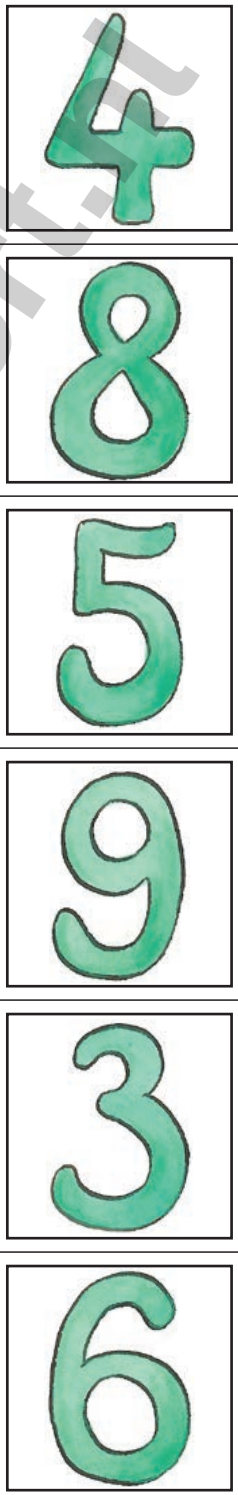

www.schoolsupport.nl

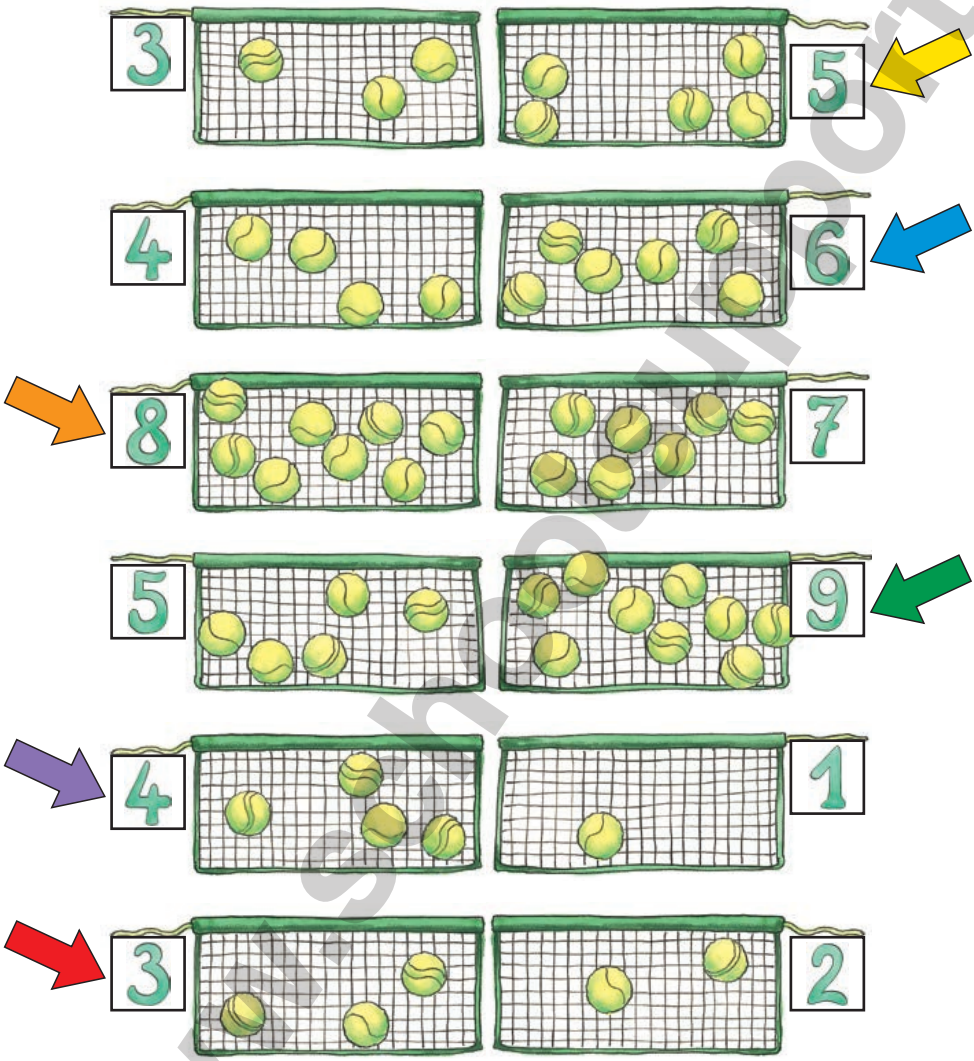

www.schoolsupport.nl

© Finken-Verlag, Duitsland

© Nederlandse bewerking: Schoolsupport - www.schoolsupport.nl/logico

Finki en Pinki tellen en vergelijken. Wie heeft meer ballonnen?

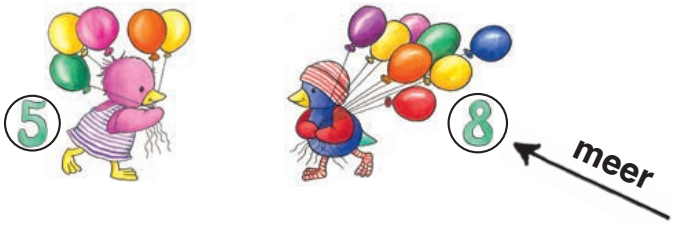

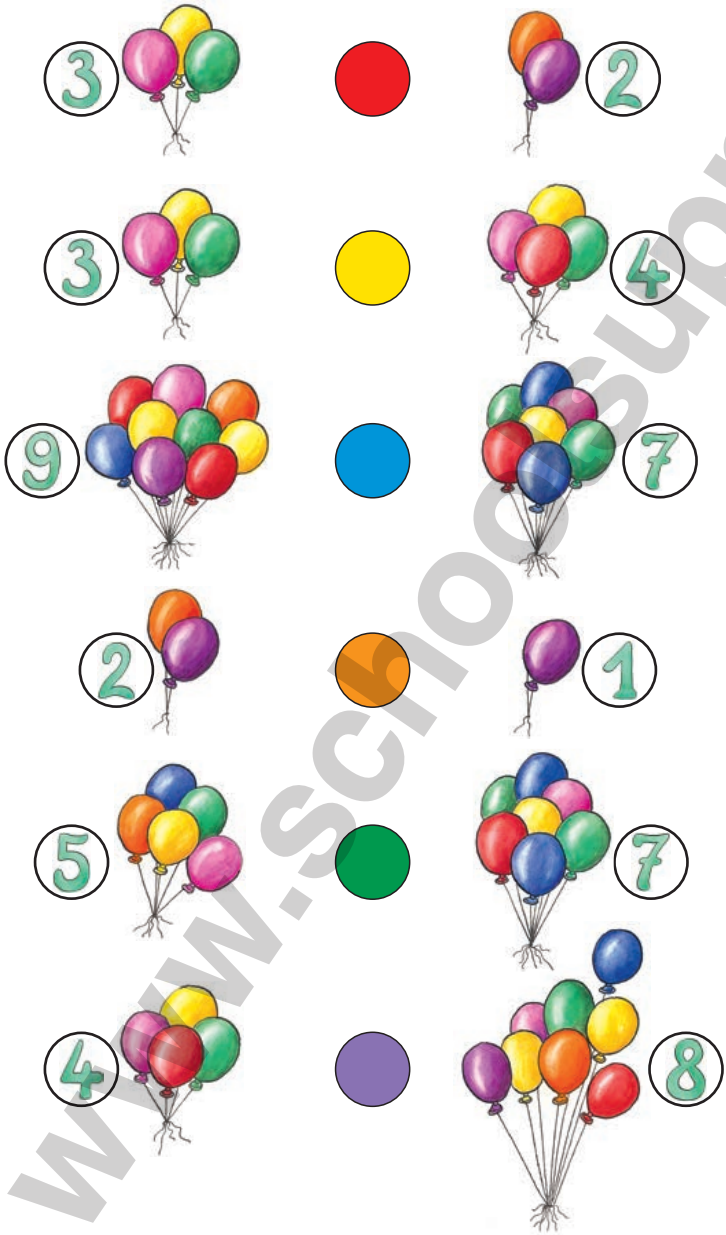

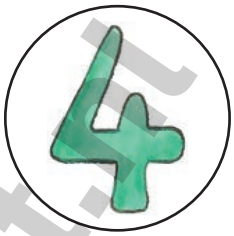

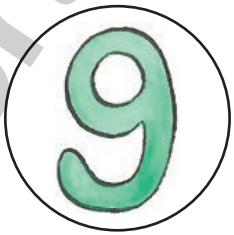

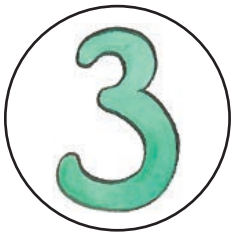

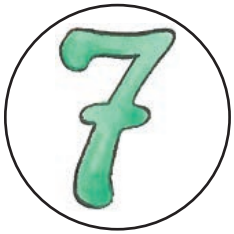

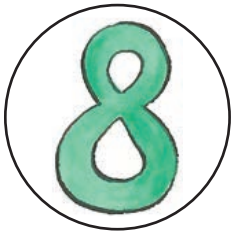

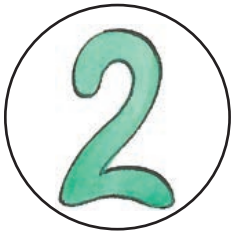

www.schoolsupport.nl

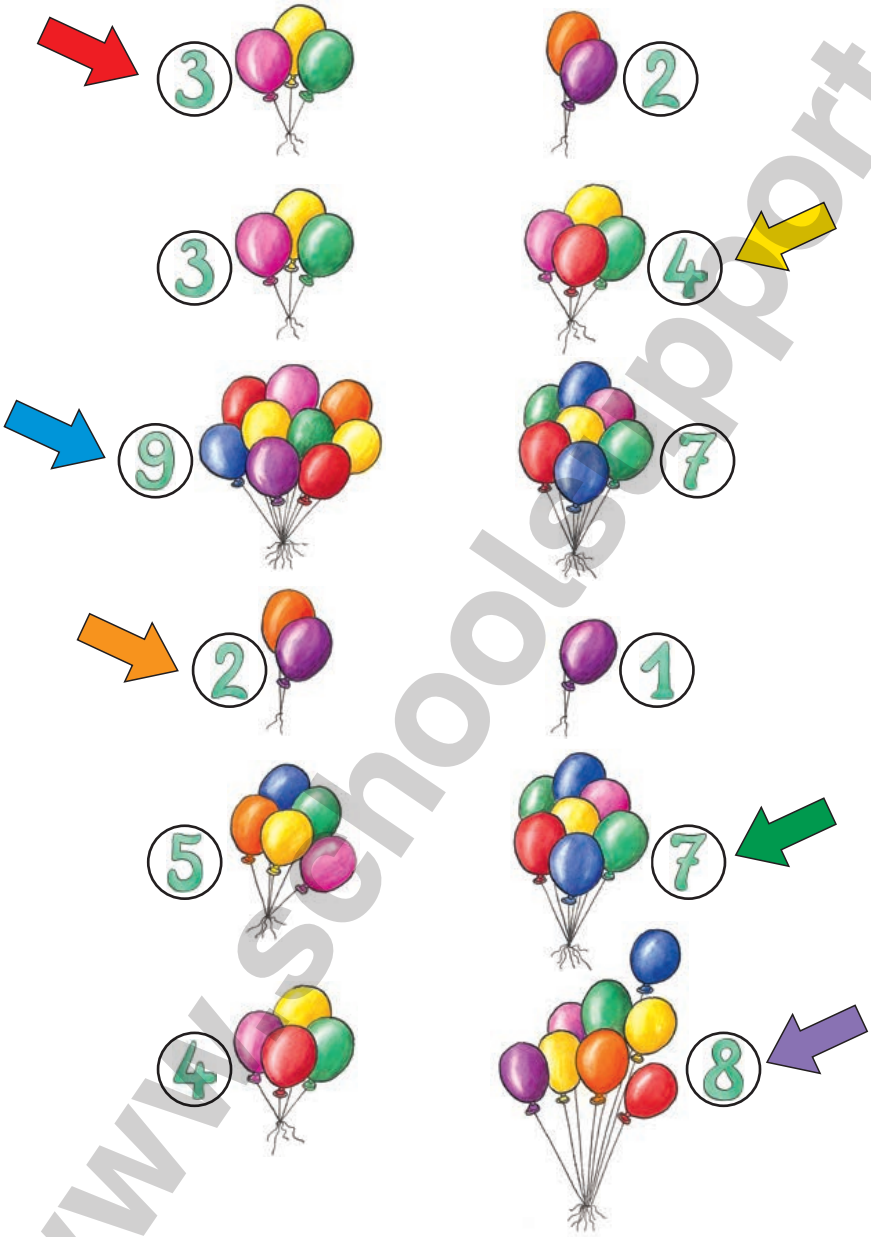

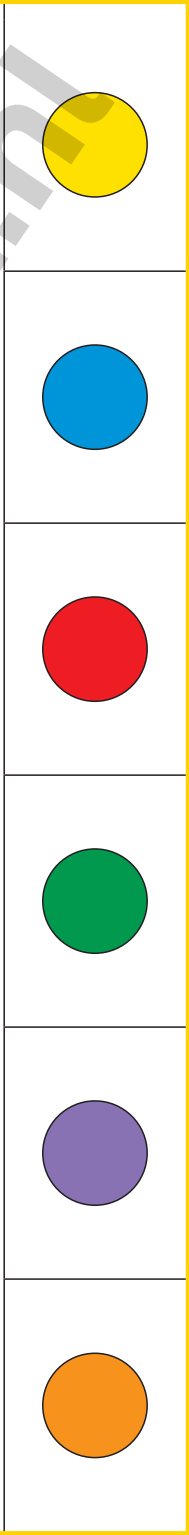

www.schoolsupport.nl

© Finken-Verlag, Duitsland

© Nederlandse bewerking: Schoolsupport - www.schoolsupport.nl/logico

Finki telt en vergelijkt.
Welke kar heeft minder dieren?

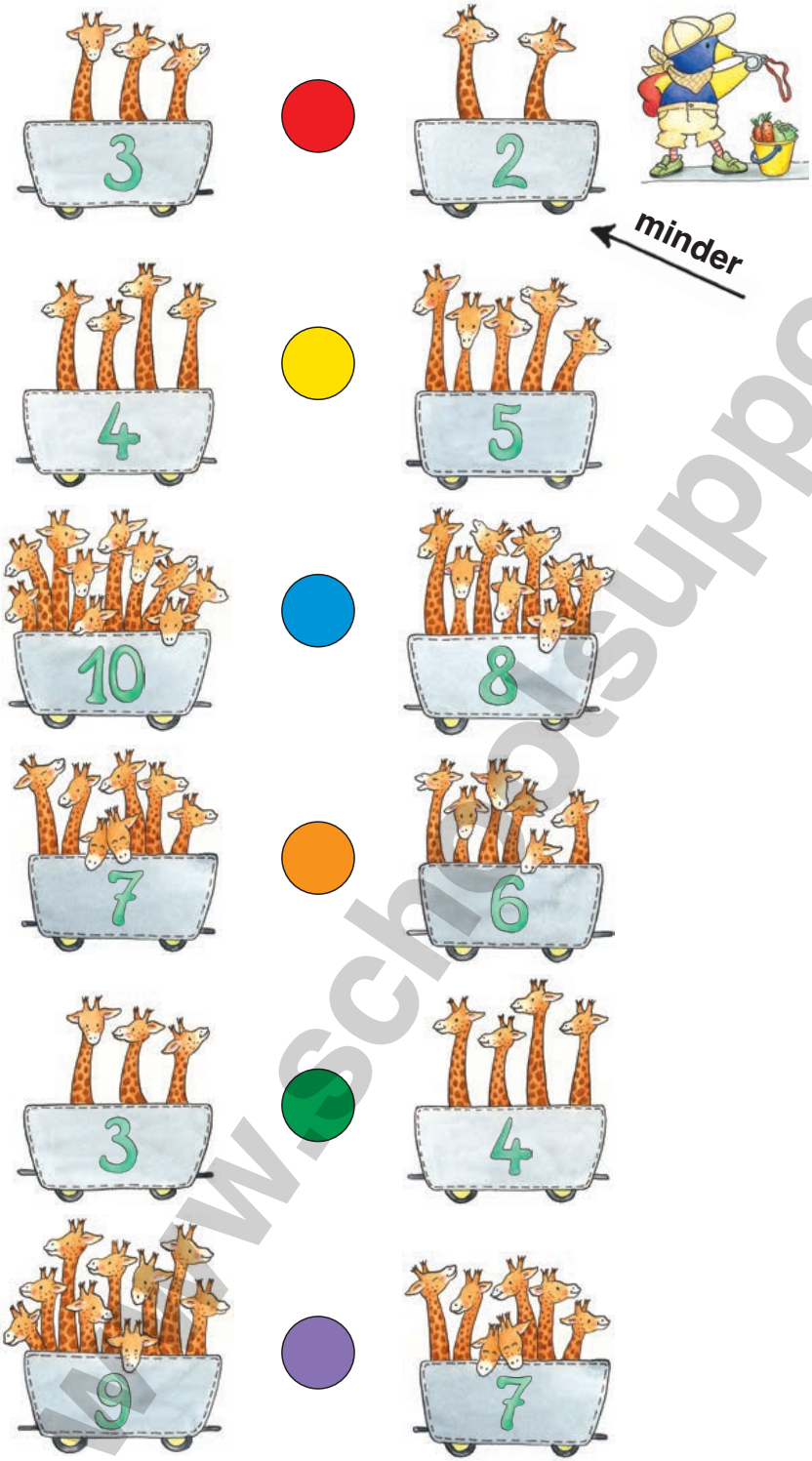

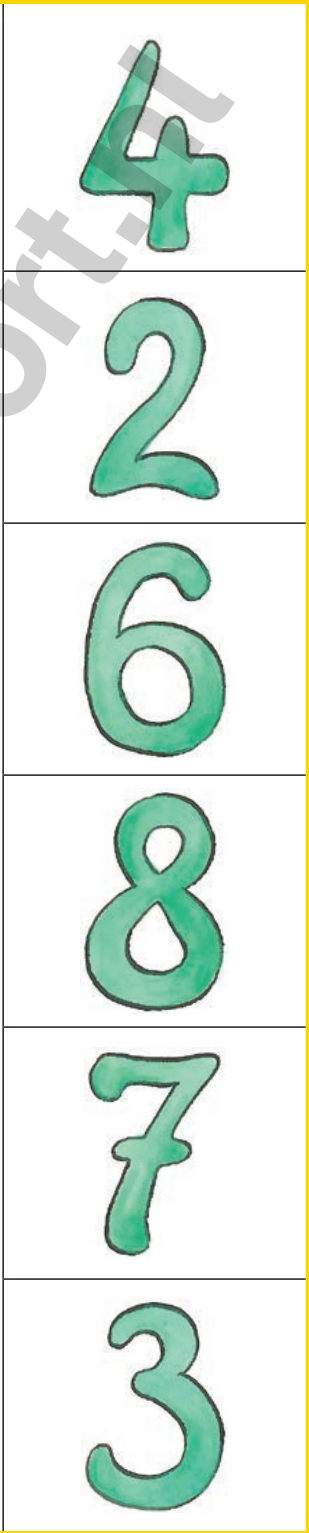

www.schoolsupport.nl

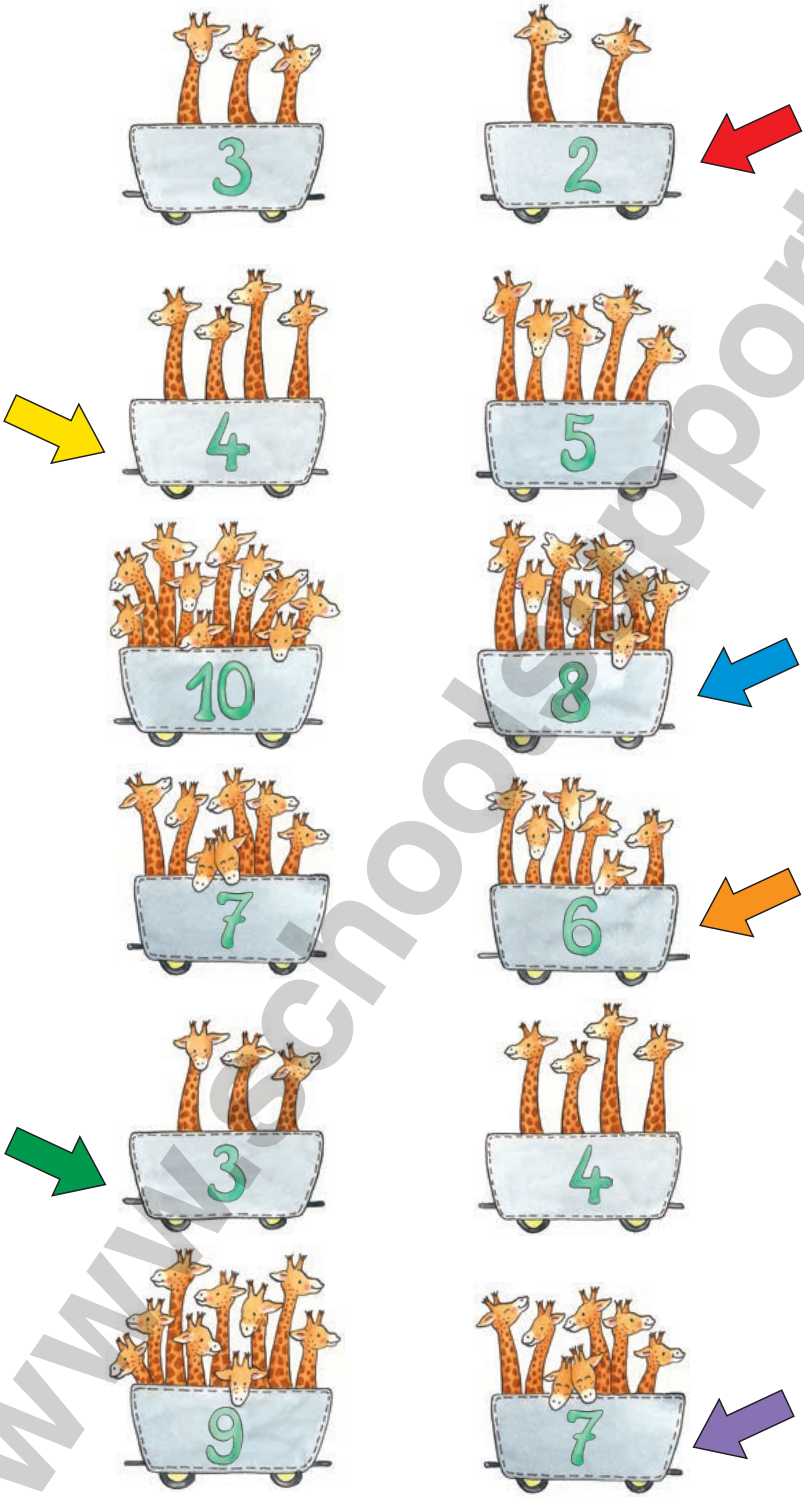

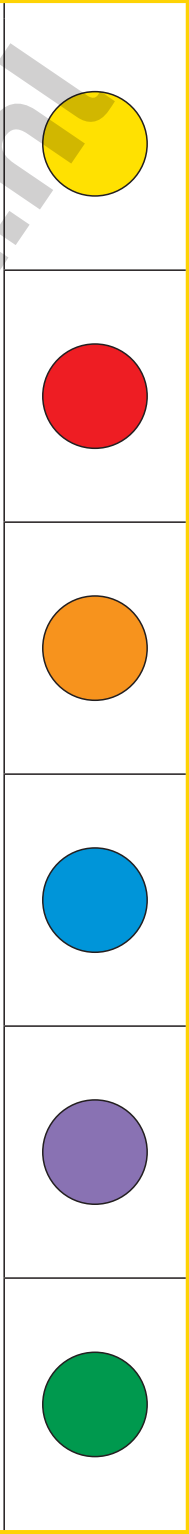

www.schoolsupport.nl

© Finken-Verlag, Duitsland

© Nederlandse bewerking: Schoolsupport - www.schoolsupport.nl/logico

Finki en Pinki tellen en vergelijken. Wie heeft minder snoepjes?

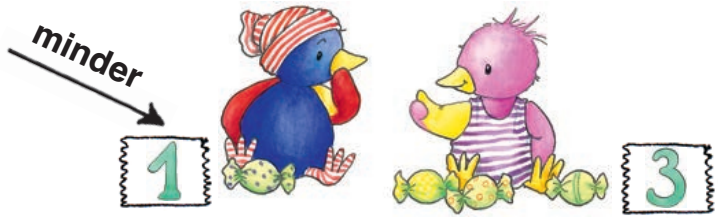

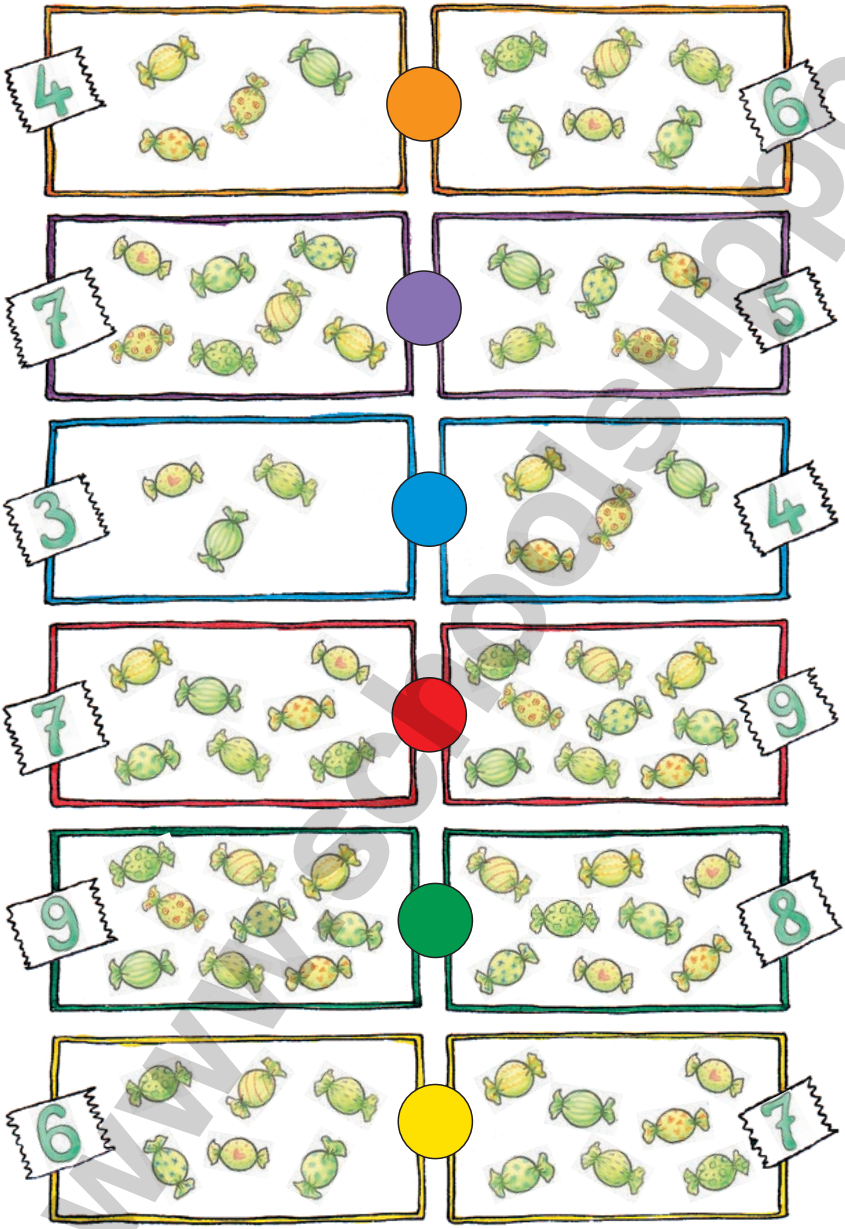

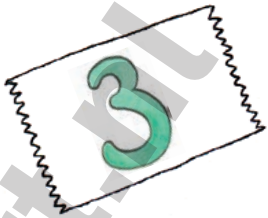

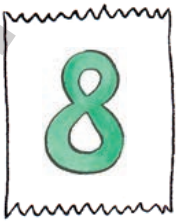

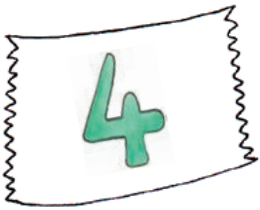

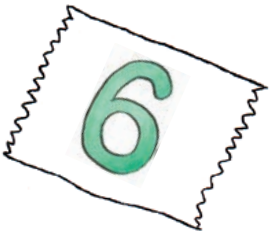

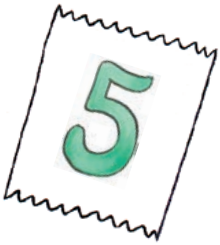

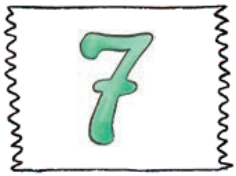

www.schoolsupport.nl

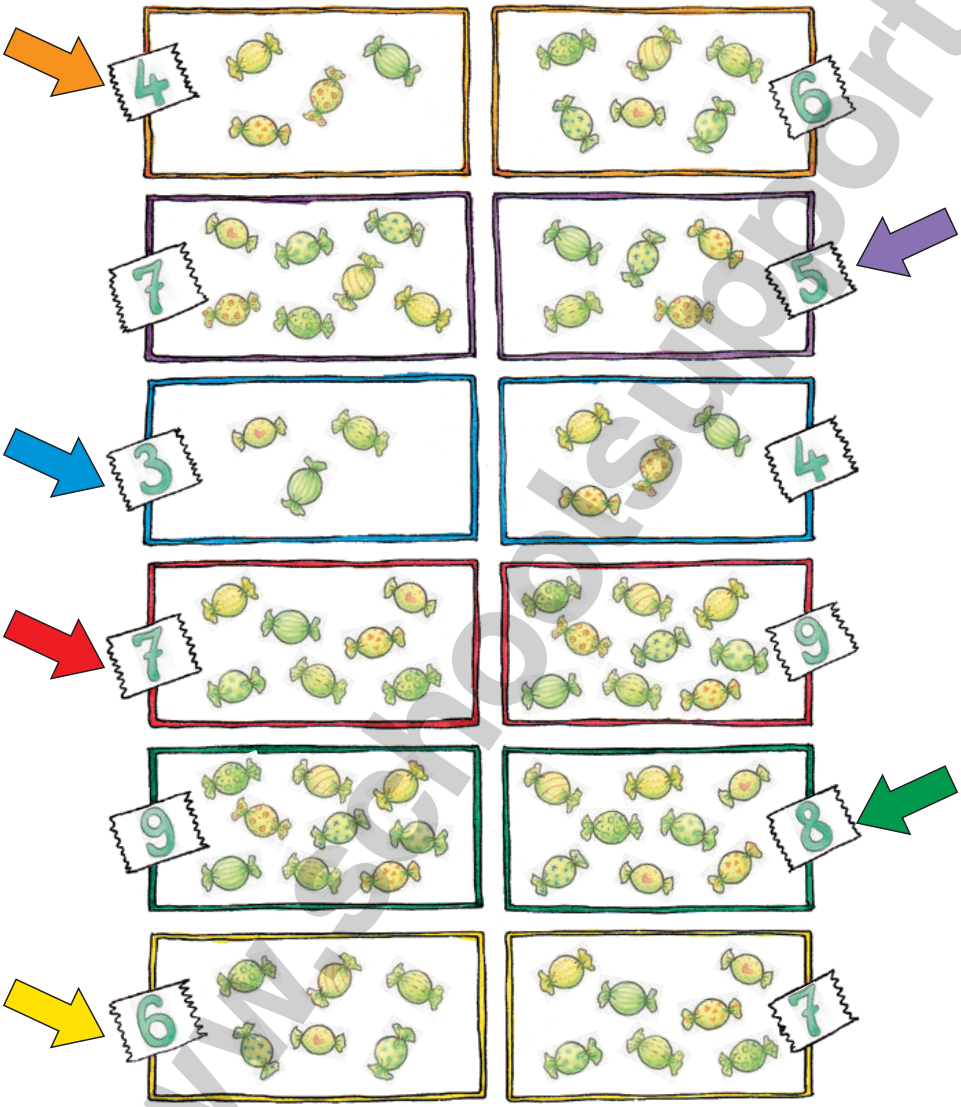

www.schoolsupport.nl

© Finken-Verlag, Duitsland

© Nederlandse bewerking: Schoolsupport - www.schoolsupport.nl/logico